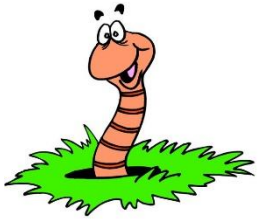

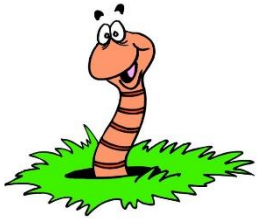

1+7=___

Gro Spire

5	6	7	8

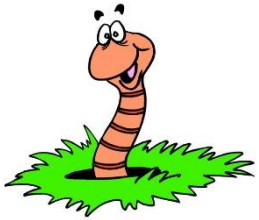

3+7=___

Gro Spire

7	8	9	10

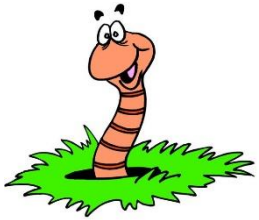

2+7=___

Gro Spire

7	8	9	10

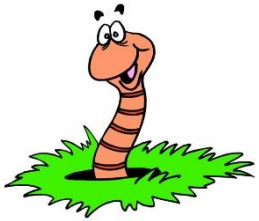

1+6=___

Gro Spire

5	6	7	8

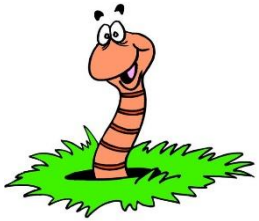

2+6=___

Gro Spire

5	6	7	8

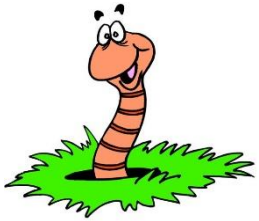

1+5=___

Gro Spire

5	6	7	8

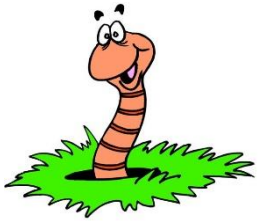

3+6=___

Gro Spire

6	7	8	9

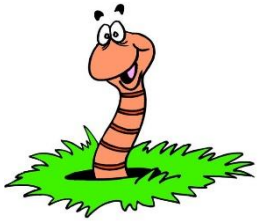

2+5=___

Gro Spire

5	6	7	8

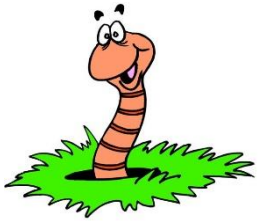

3+5=___

Gro Spire

5	6	7	8

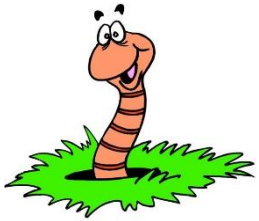

5+5=___

Gro Spire

7	8	9	10

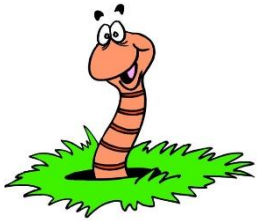

4+5=___

Gro Spire

6	7	8	9

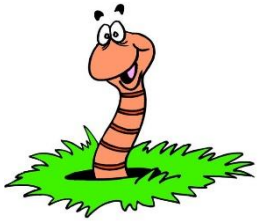

1+4=___

Gro Spire

5	6	7	8

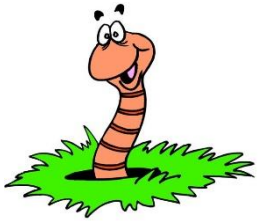

2+4=___

Gro Spire

5	6	7	8

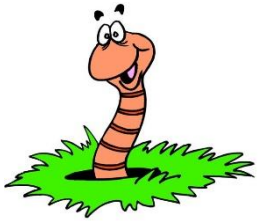

4+4=___

Gro Spire

5	6	7	8

3+4=___

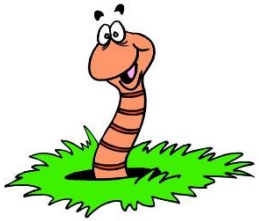

Gro Spire

5	6	7	8

5+4=___

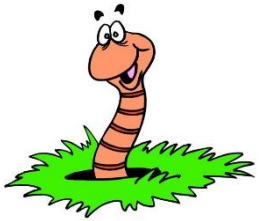

Gro Spire

6	7	8	9

6+4=___

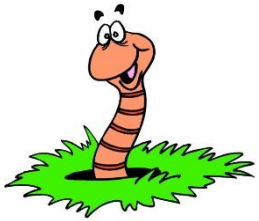

Gro Spire

7	8	9	10

2+3=___

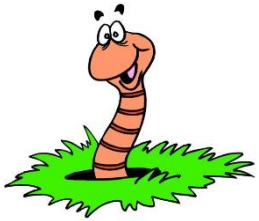

Gro Spire

2	3	4	5

1+3=___

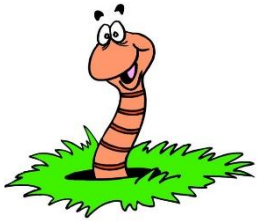

Gro Spire

3	4	5	6

3+3=___

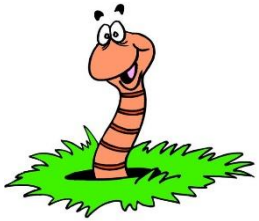

Gro Spire

3	4	5	6

4+3=___

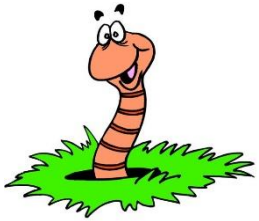

Gro Spire

5	6	7	8

6+3=___

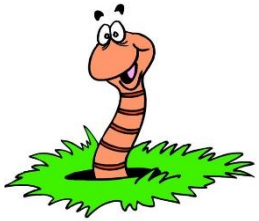

Gro Spire

7	8	9	10

5+3=___

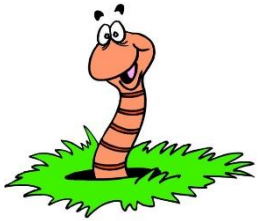

Gro Spire

5	6	7	8

7+3=___

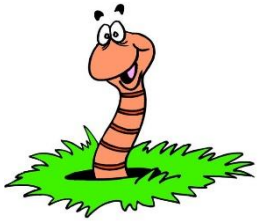

Gro Spire

7	8	9	10

1+2=___

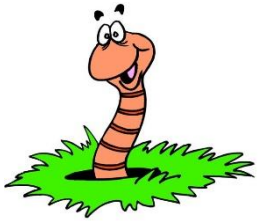

Gro Spire

1	2	3	4

3+2=___

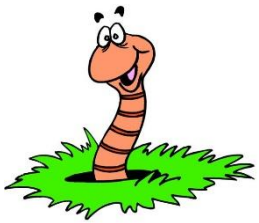

Gro Spire

3	4	5	6

2+2=___

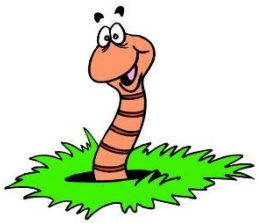

Gro Spire

1	2	3	4

4+2=___

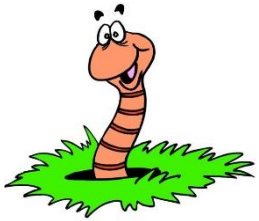

Gro Spire

4	5	6	7

5+2=___

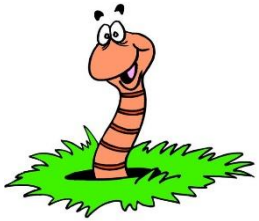

Gro Spire

5	6	7	8

7+2=___

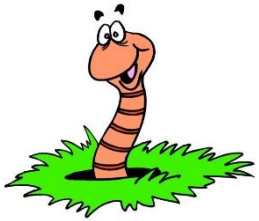

Gro Spire

7	8	9	10

6+2=___

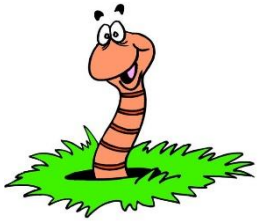

Gro Spire

5	6	7	8

8+2=___

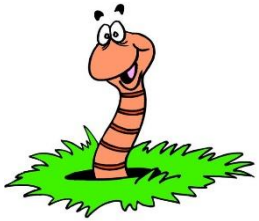

Gro Spire

7	8	9	10

1+1=___

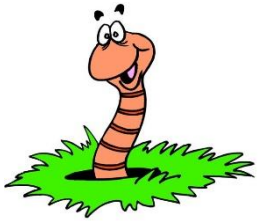

Gro Spire

1	2	3	4

1+3=___

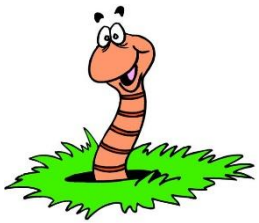

Gro Spire

1	2	3	4

1+2=___

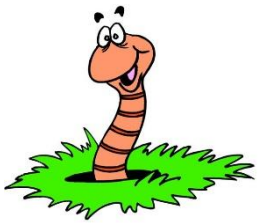

Gro Spire

1	2	3	4

1+4=___

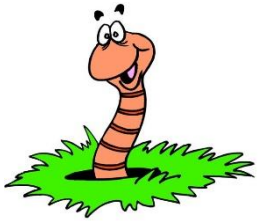

Gro Spire

3	4	5	6

1+5=___

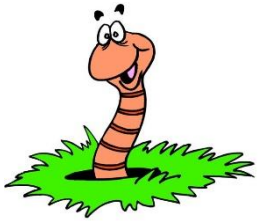

Gro Spire

4	5	6	7

1+7=___

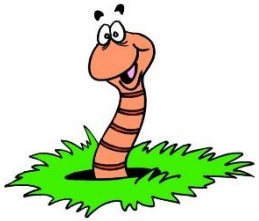

Gro Spire

5	6	7	8

1+6=___

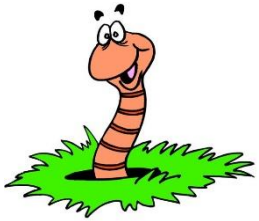

Gro Spire

5	6	7	8

0+1=___

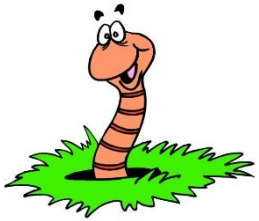

Gro Spire

0	1	2	3

0+2=___

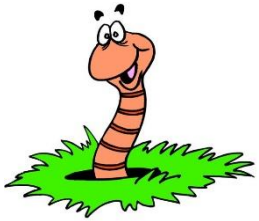

Gro Spire

0	1	2	3

0+4=___

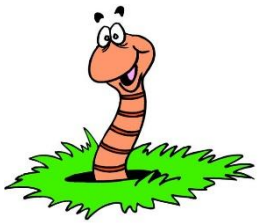

Gro Spire

2	3	4	5

0+3=___

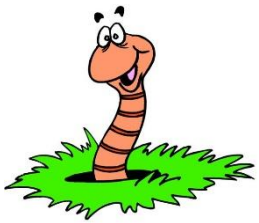

Gro Spire

0	1	2	3

0+5=___

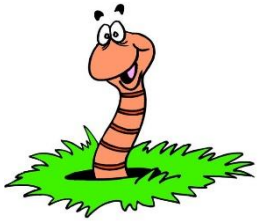

Gro Spire

2	3	4	5

0+6=___

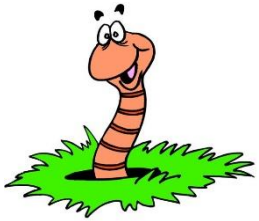

Gro Spire

4	5	6	7

0+8=___

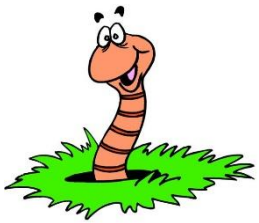

Gro Spire

7	8	9	10

0+7=___

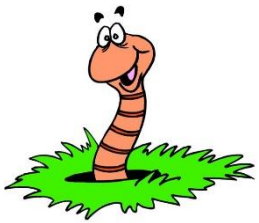

Gro Spire

6	7	8	9

0+9=___

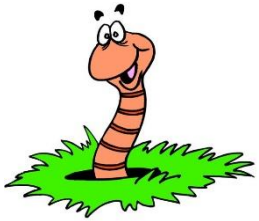

Gro Spire

7	8	9	10

0+10=___

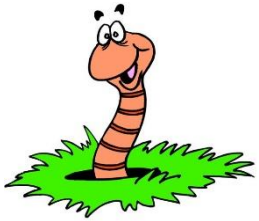

Gro Spire

7	8	9	10

1+9=___

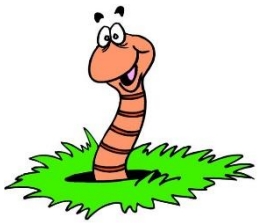

Gro Spire

7	8	9	10

1+8=___

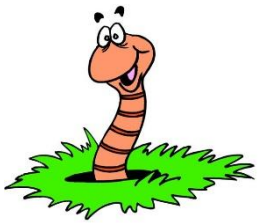

Gro Spire

7	8	9	10

0+1=___

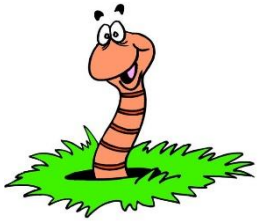

Gro Spire

0	1	2	3

1+1=___

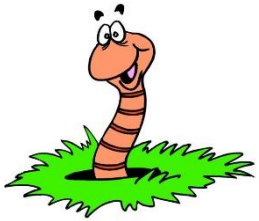

Gro Spire

0	1	2	3

3+1=___

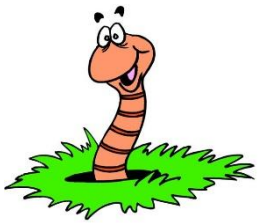

Gro Spire

3	4	5	6

2+1=___

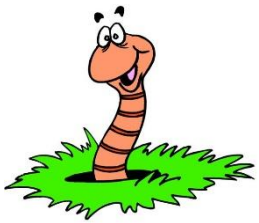

Gro Spire

0	1	2	3

4+1=___

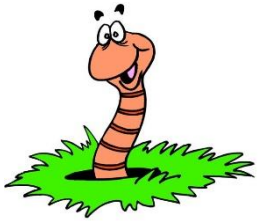

Gro Spire

3	4	5	6

5+1=___

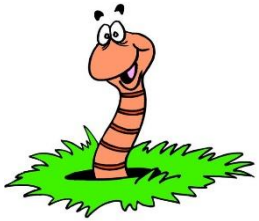

Gro Spire

3	4	5	6

7+1=___

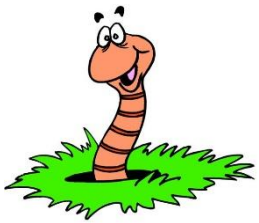

Gro Spire

7	8	9	10

6+1=___

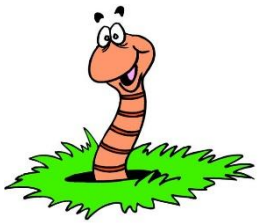

Gro Spire

5	6	7	8

8+1=___

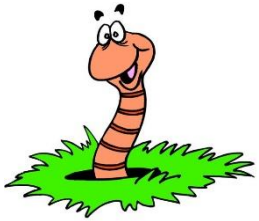

Gro Spire

7	8	9	10

9+1=___

GroSpire

7	8	9	10