Hva er tallet?

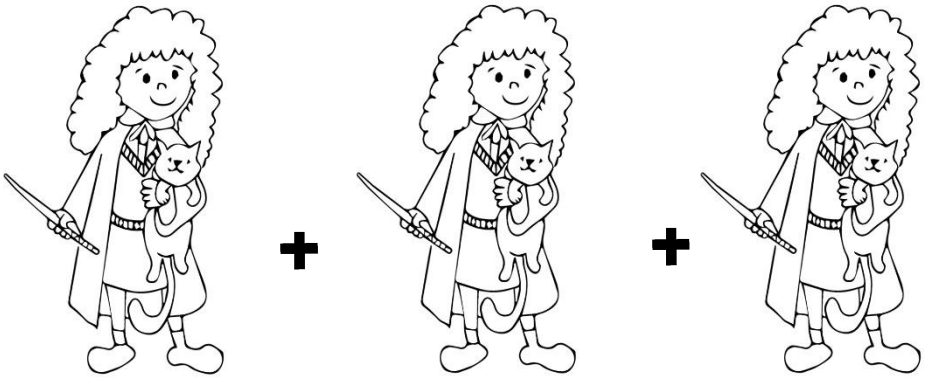

+ + = 42

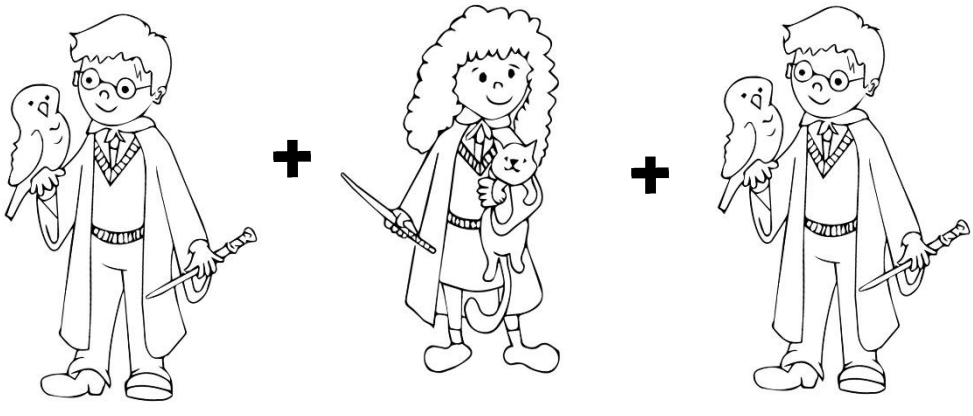

+ + = 28

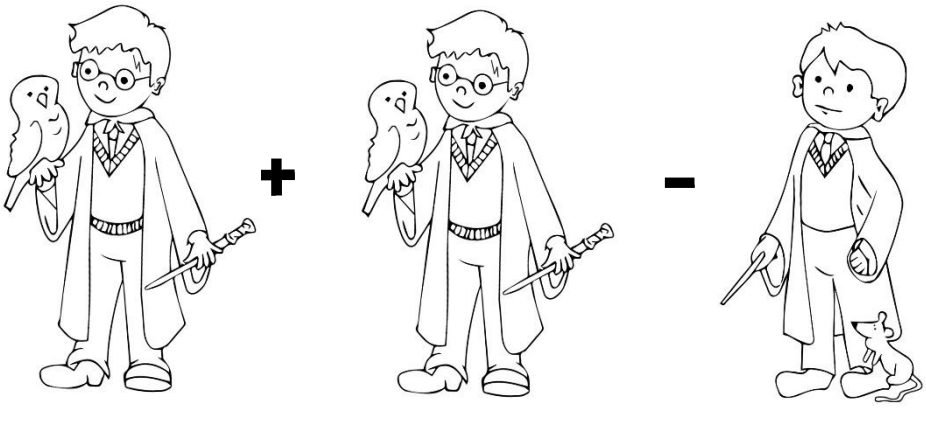

+ - = 8

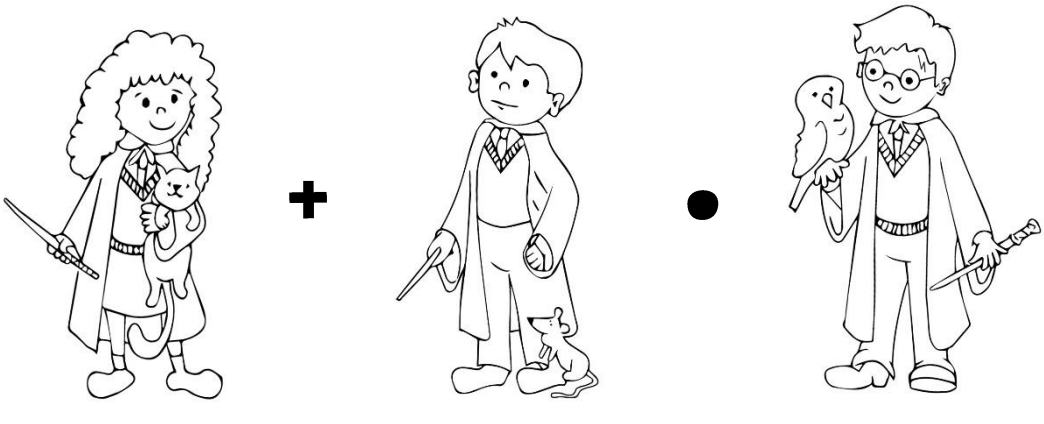

+ • = ?

SpiRE

Hva er tallet?

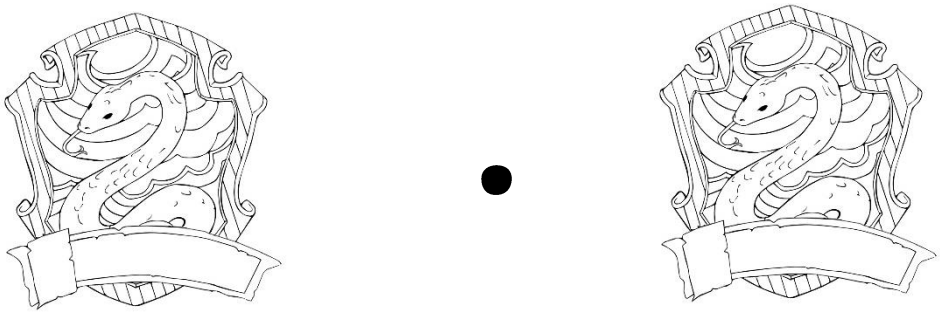

= 64

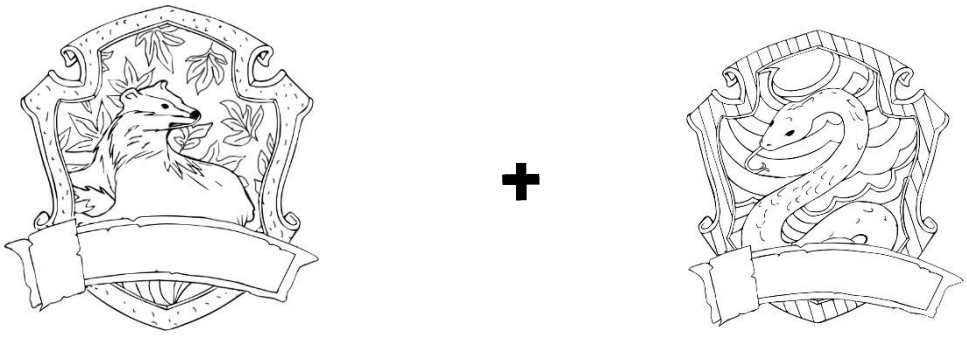

= 29

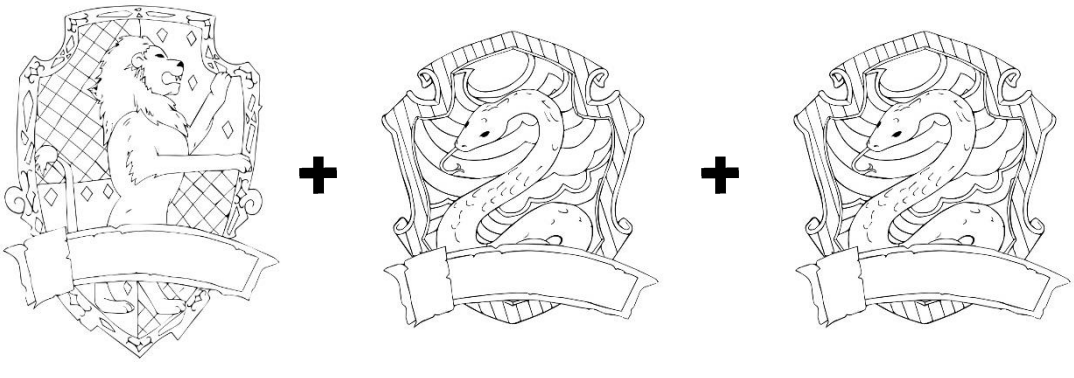

= 40

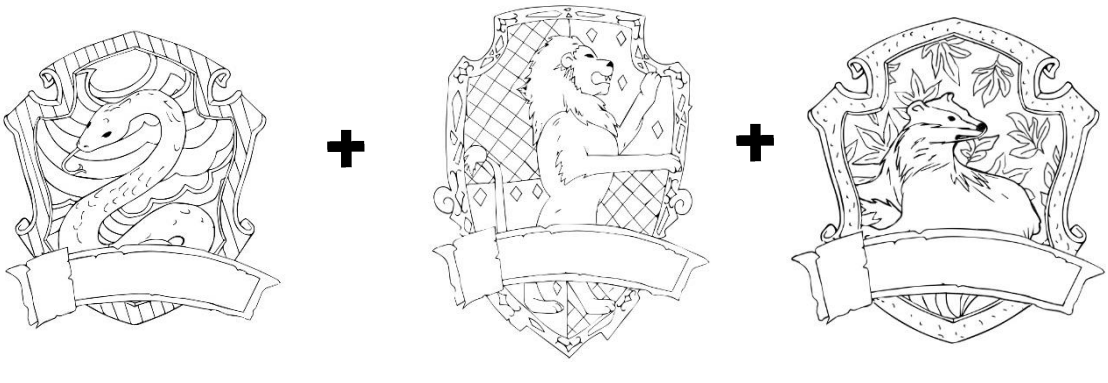

= ?

www.spireserien.no

Hva er tallet?

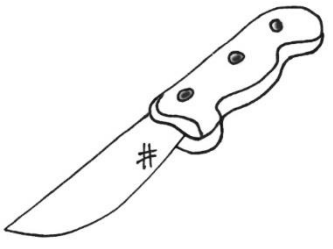
+
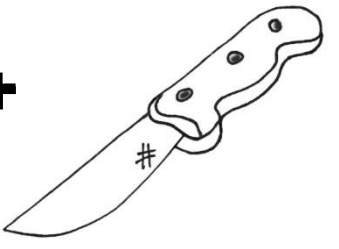
+
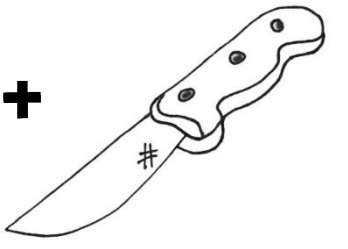
= 27

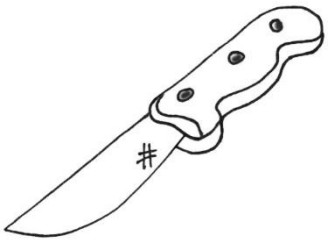
+
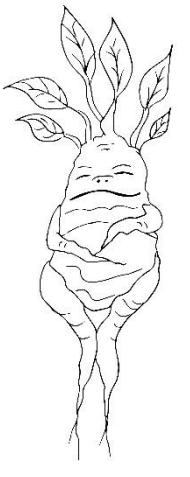
+
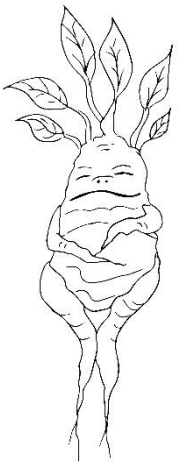
= 19

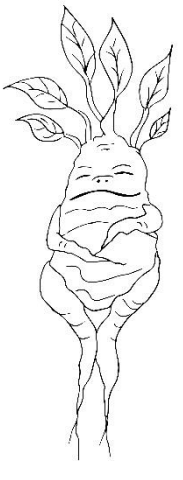
-
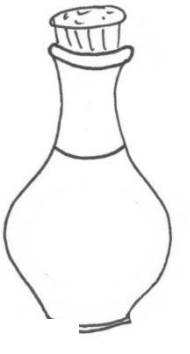
= 1

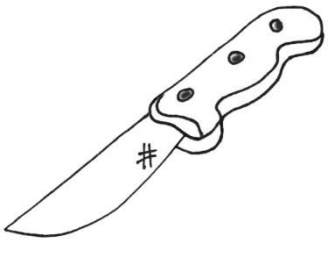
+
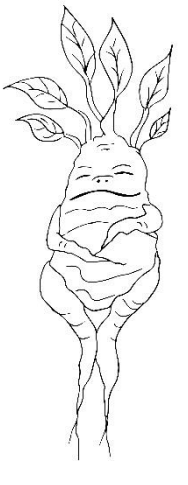
+
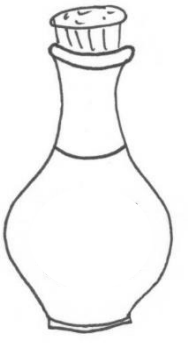
= ?

www.spireserien.no

Hva er tallet?

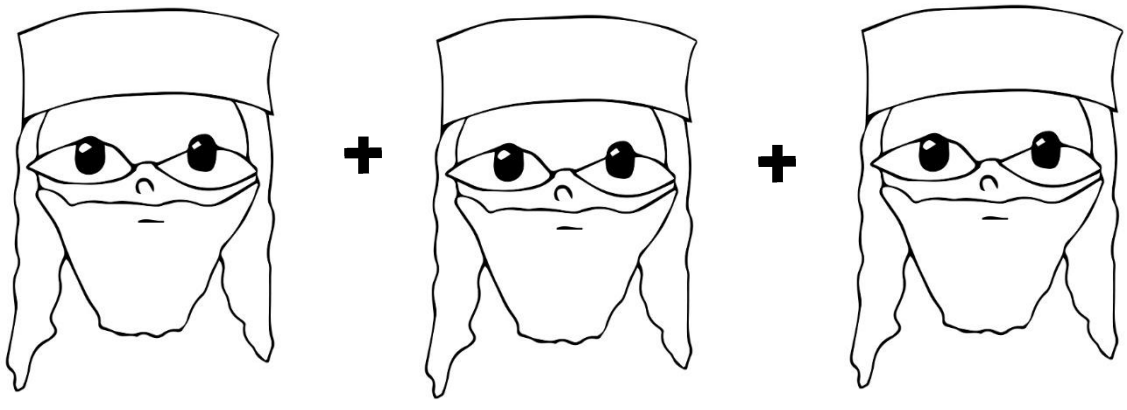

= 60

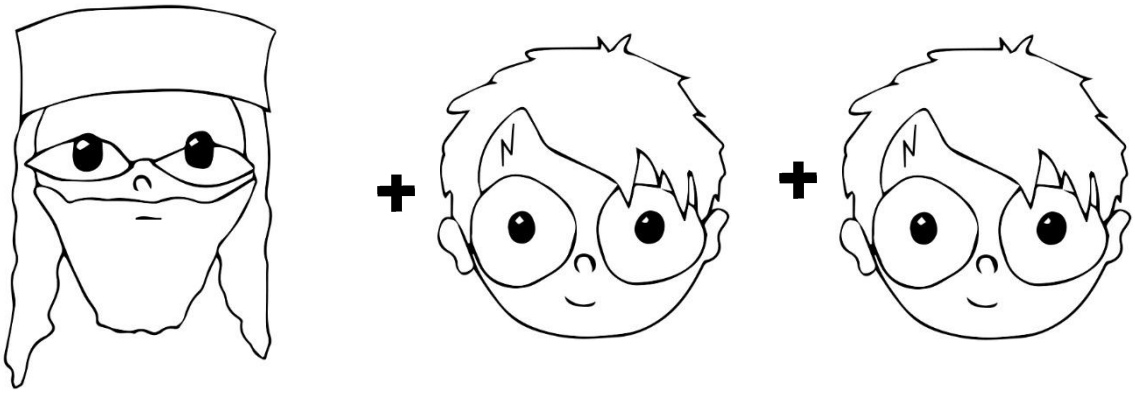

= 26

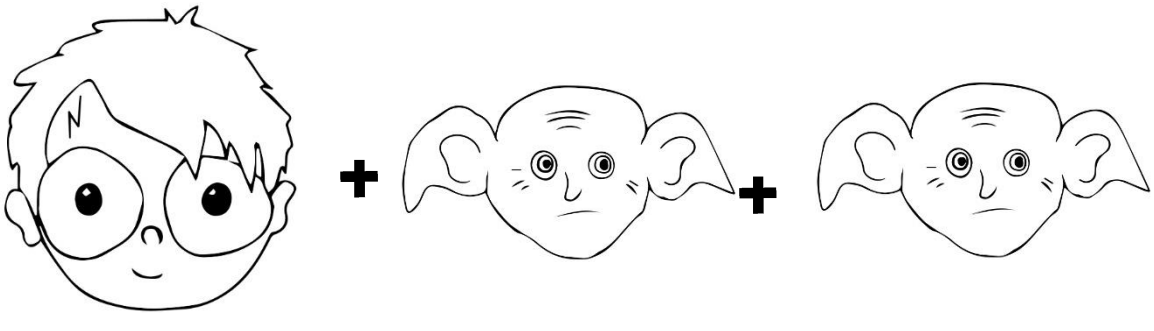

= 7

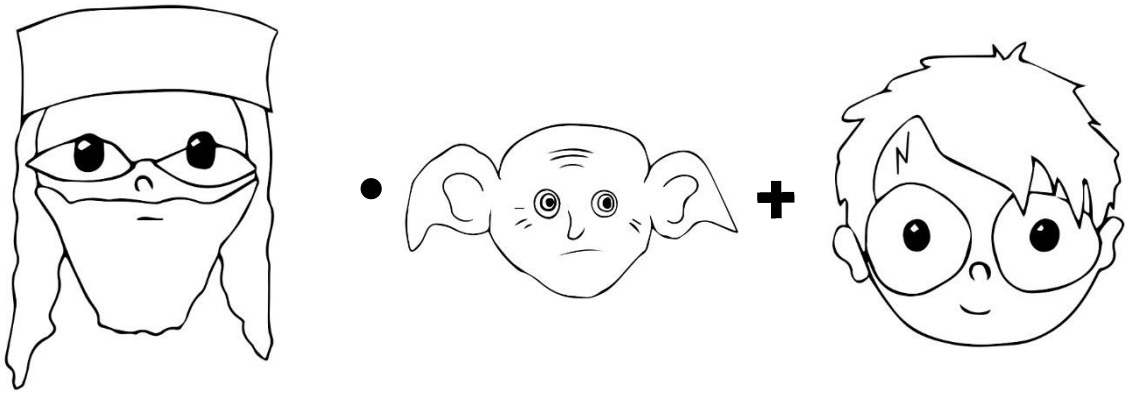

= ?

www.spireserien.no