# Sommerfugl plusskort

**Forarbeid:**

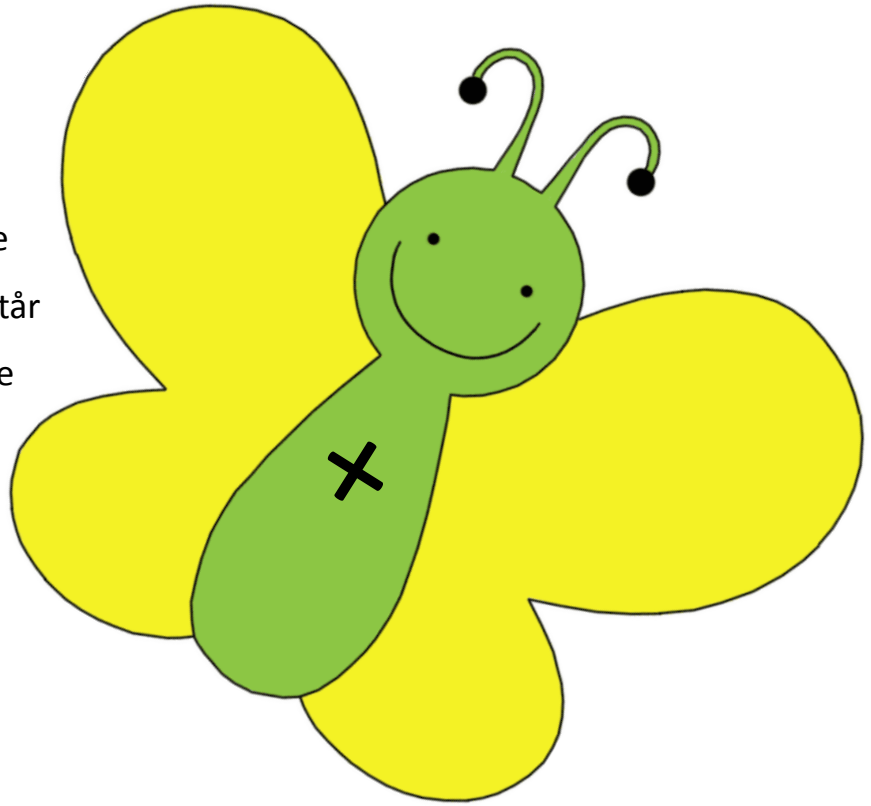

Print ut kortene på papir og klipp dem ut.

Legg for- og bakside sammen og laminer dem.

**Fremgangsmåte:**

Elevene skal summere antall ROSA prikker på sommerfuglen. Svaret kan de enten skrive på et ark eller finne tallkortet som har samme verdi. Fasiten står på baksiden av kortet. Øv elevene i å si hvilken mengde som er på hver side og å bruke pluss, f.eks 3 prikker pluss 2 prikker blir 5 prikker til sammen.

**Målsetting:**

Introduksjon av plusstegn. Kortene gir elevene øvelsen i å summere to mengder på hver sin side av et plusstegn.

Lykke til!

Hilsen Spire Gro

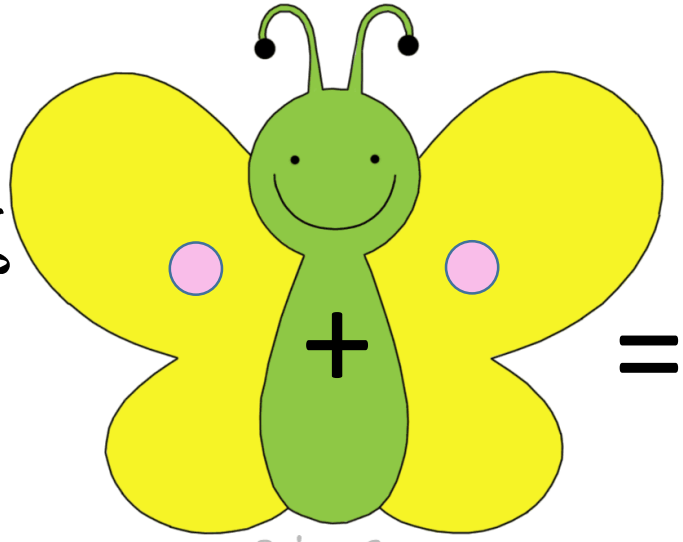

Hvor mange prikker

+ =

Spire Gro

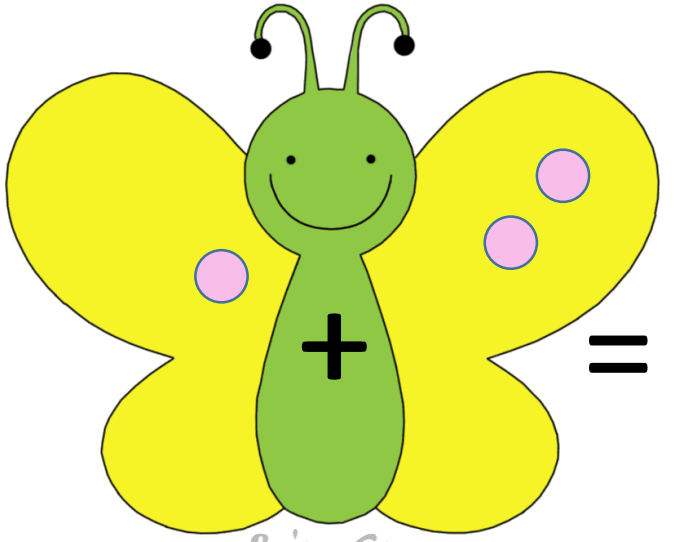

Hvor mange prikker

+ =

Spire Gro

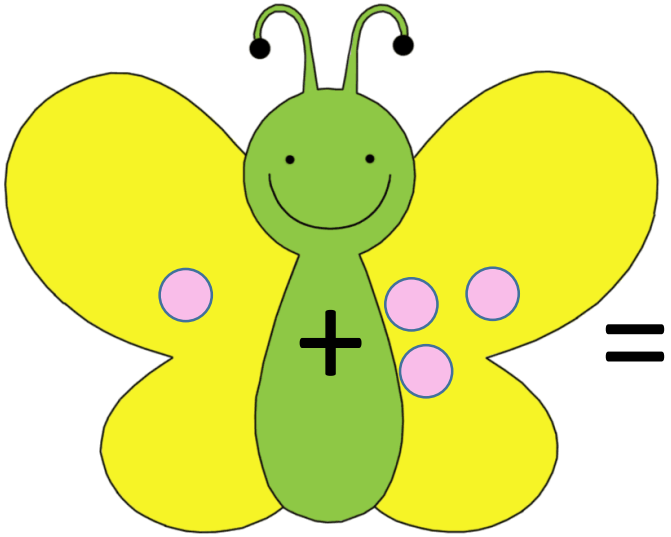

Hvor mange prikker

+ =

Spire Gro

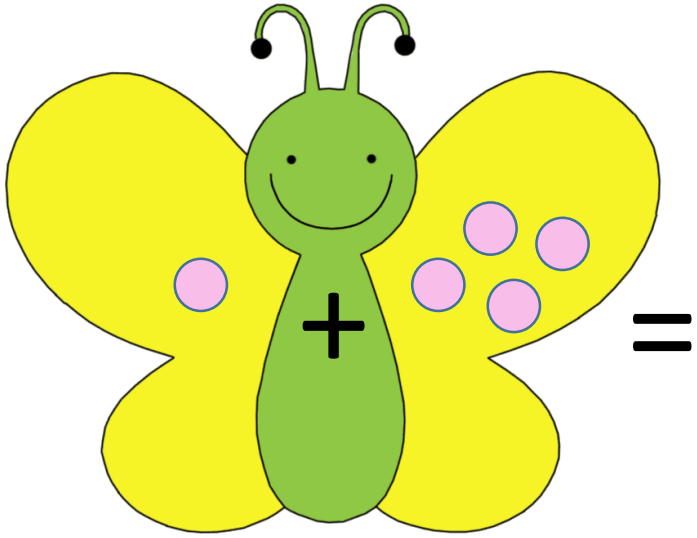

Hvor mange prikker

+ =

Spire Gro

Hvor mange prikker

3

Spire Gro

Hvor mange prikker

2

Spire Gro

Hvor mange prikker

5

Spire Gro

Hvor mange prikker

4

Spire Gro

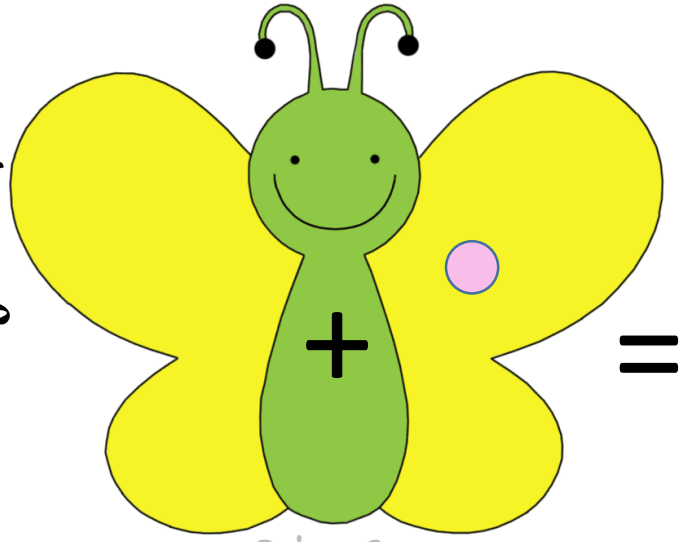

Hvor mange rosa prikker

+ =

Spire Gro

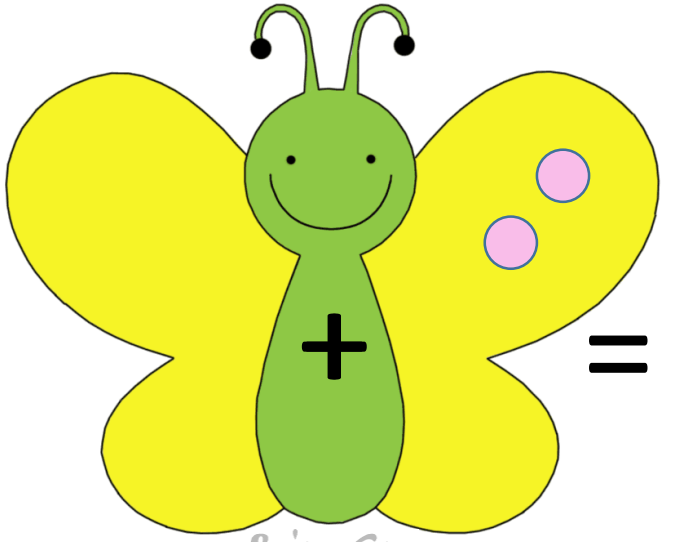

Hvor mange rosa prikker

+ =

Spire Gro

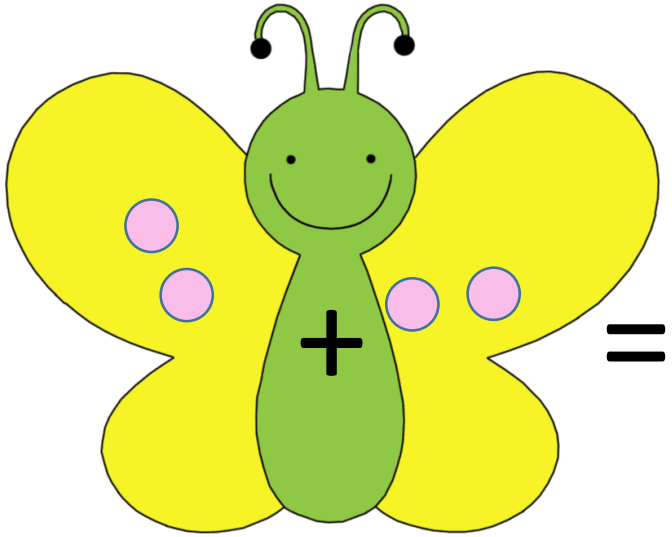

Hvor mange rosa prikker

+ =

Spire Gro

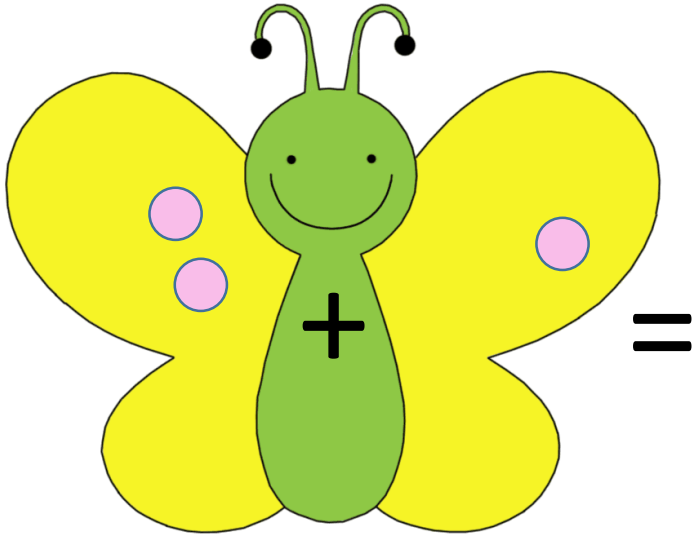

Hvor mange rosa prikker

+ =

Spire Gro

2

Spire Gro

1

Spire Gro

3

Spire Gro

4

Spire Gro

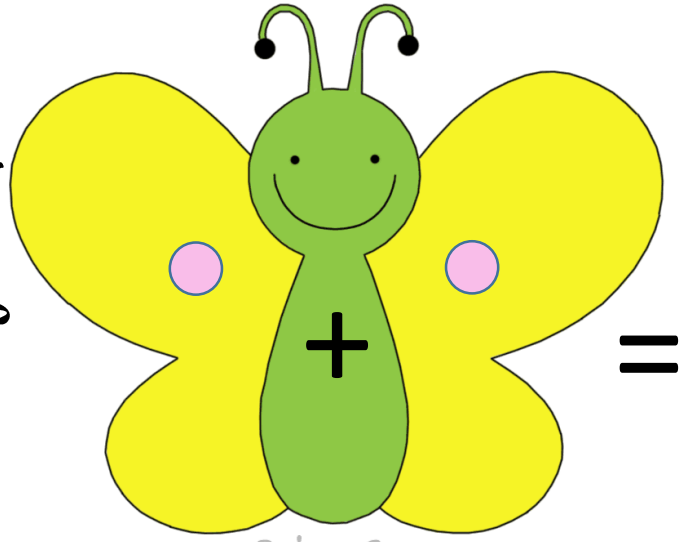

Hvor mange rosa prikker

Spire Gro

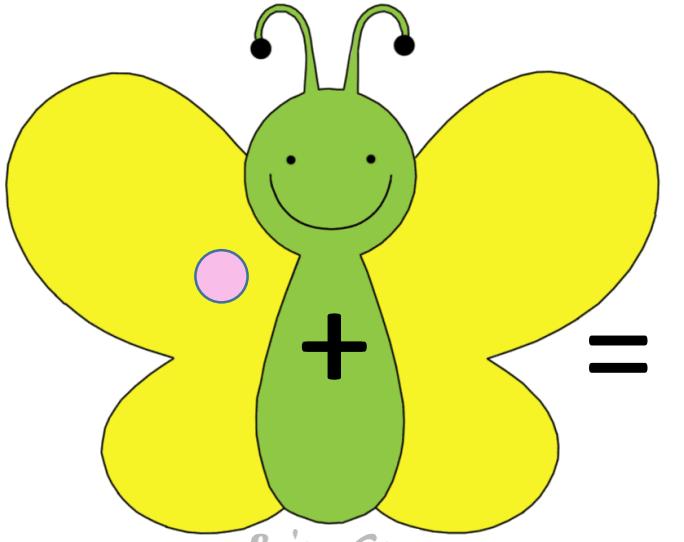

Hvor mange rosa prikker

Spire Gro

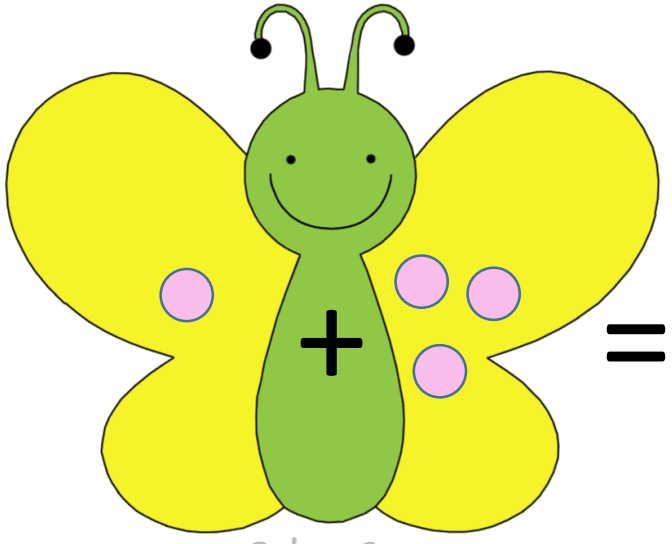

Hvor mange rosa prikker

Spire Gro

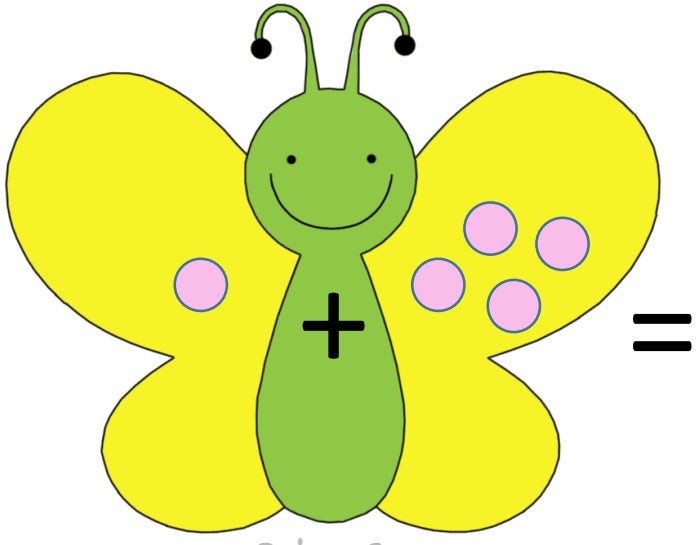

Hvor mange rosa prikker

Spire Gro

1

Spire Gro

2

Spire Gro

4

Spire Gro

5

Spire Gro

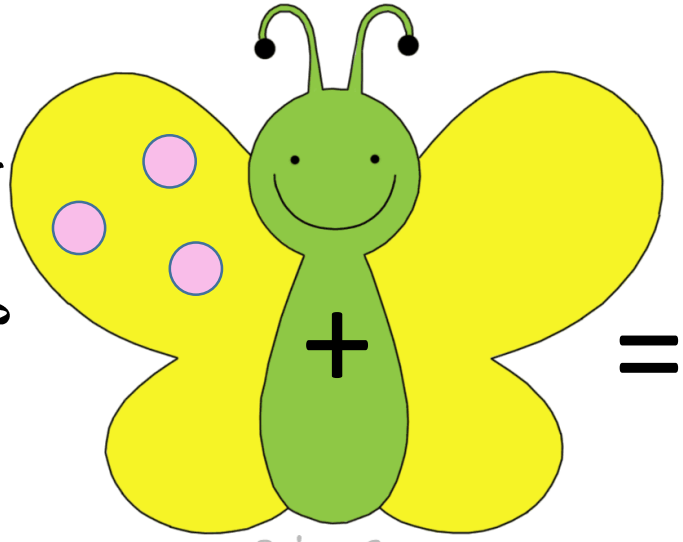

Hvor mange rosa prikker

+ =

Spire Gro

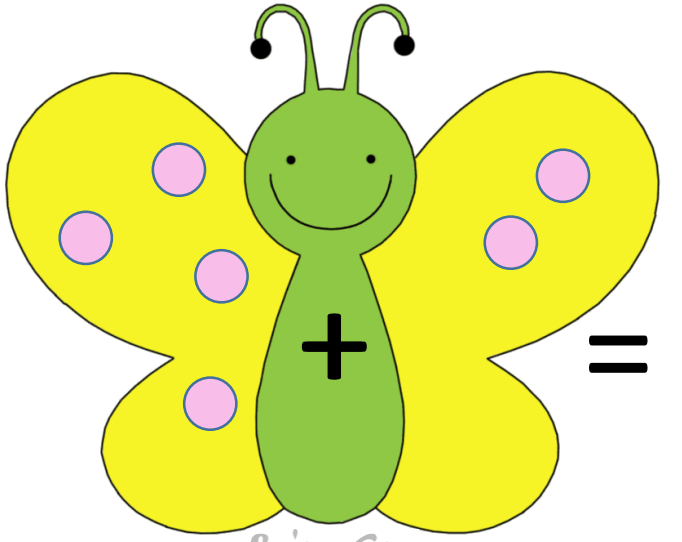

Hvor mange rosa prikker

+ =

Spire Gro

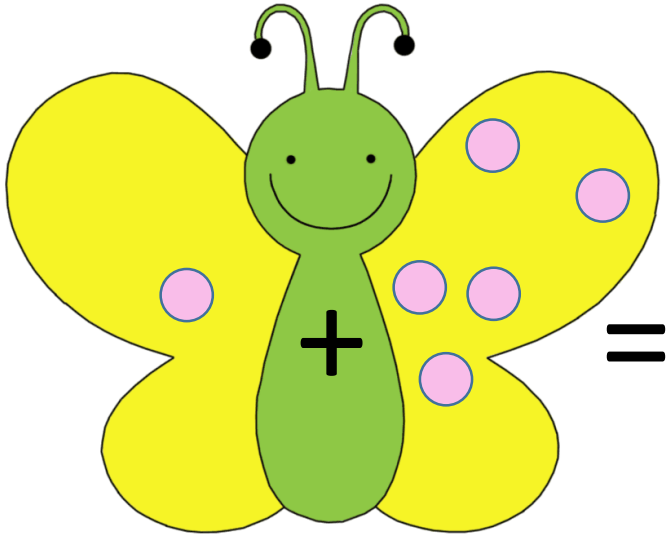

Hvor mange rosa prikker

+ =

Spire Gro

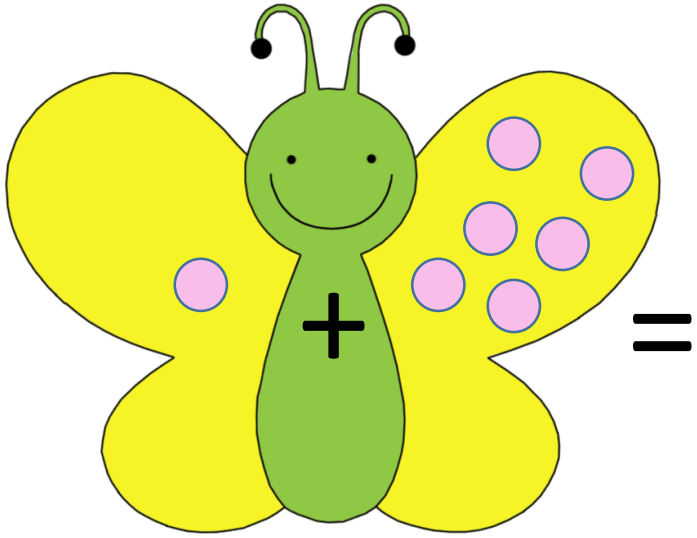

Hvor mange rosa prikker

+ =

Spire Gro

6

Spire Gro

3

Spire Gro

7

Spire Gro

6

Spire Gro

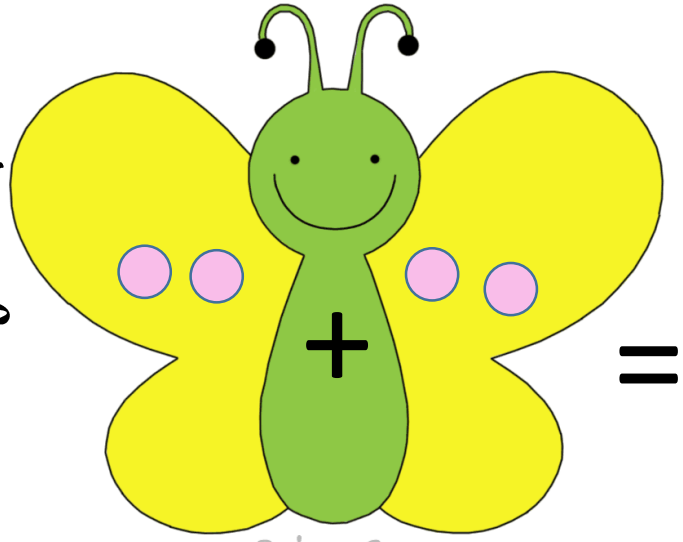

Hvor mange rosa prikker

+ =

Spire Gro

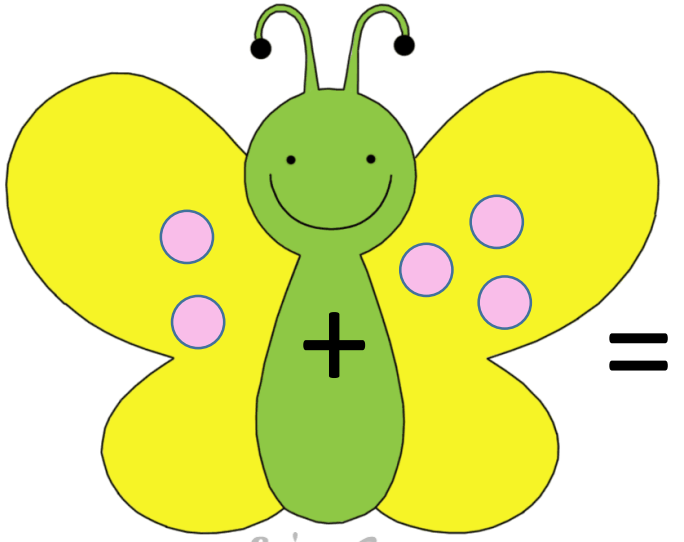

Hvor mange rosa prikker

+ =

Spire Gro

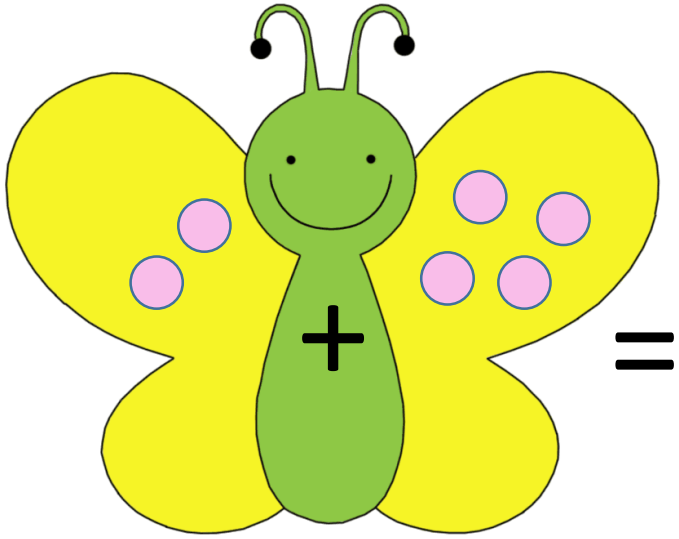

Hvor mange rosa prikker

+ =

Spire Gro

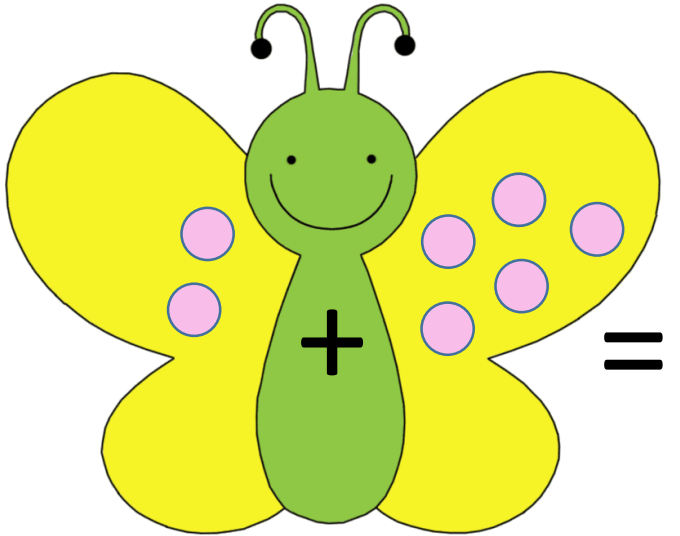

Hvor mange rosa prikker

+ =

Spire Gro

5

Spire Gro

4

Spire Gro

7

Spire Gro

6

Spire Gro

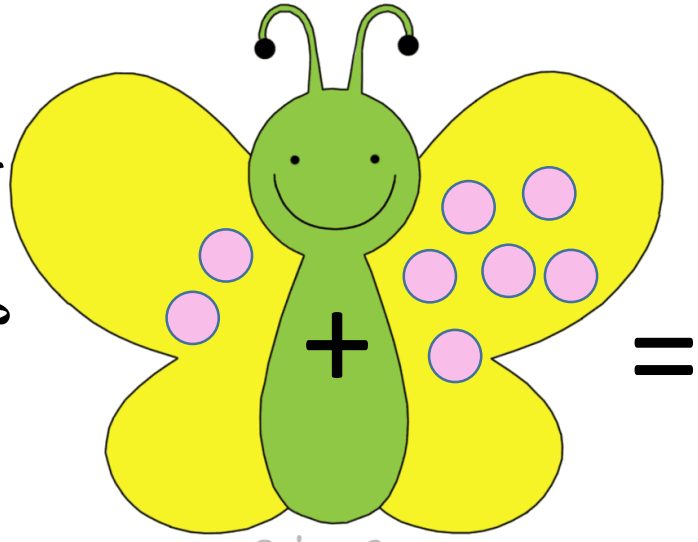

Hvor mange rosa prikker

Spire Gro

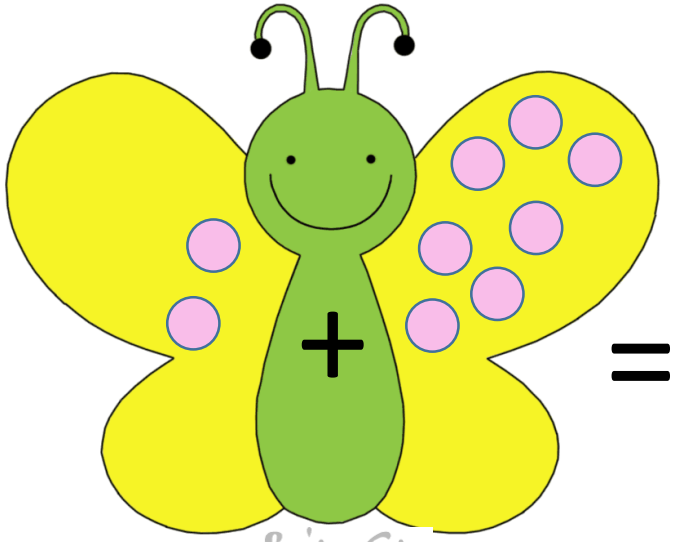

Hvor mange rosa prikker

Spire Gro

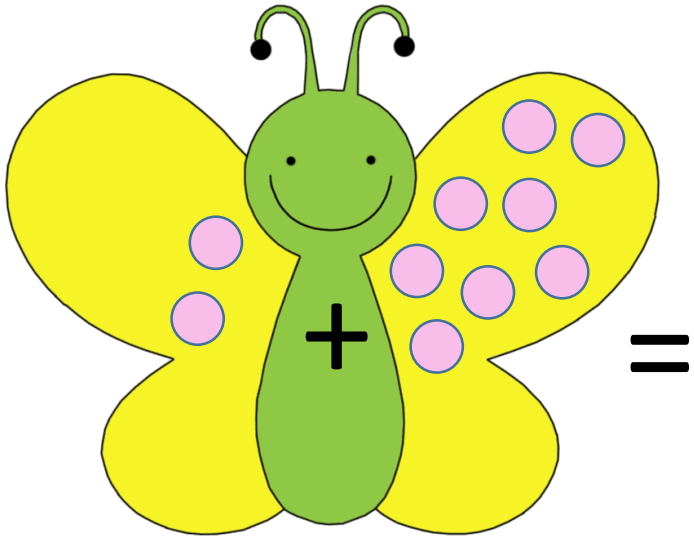

Hvor mange rosa prikker

Spire Gro

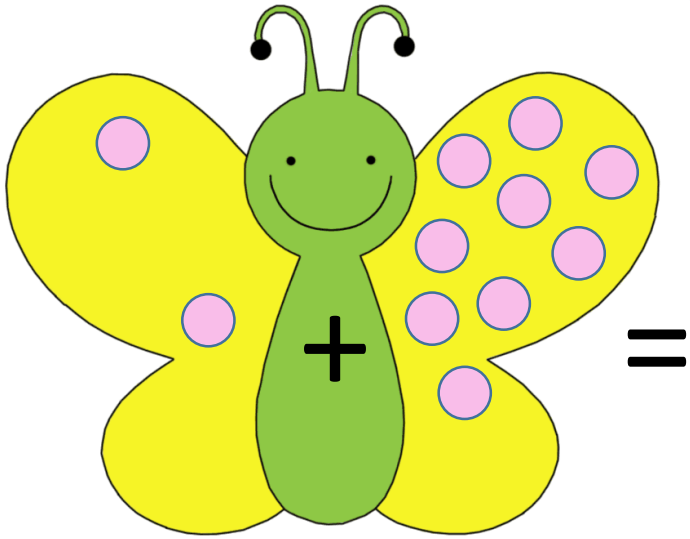

Hvor mange rosa prikker

Spire Gro

9

Spire Gro

8

Spire Gro

11

Spire Gro

10

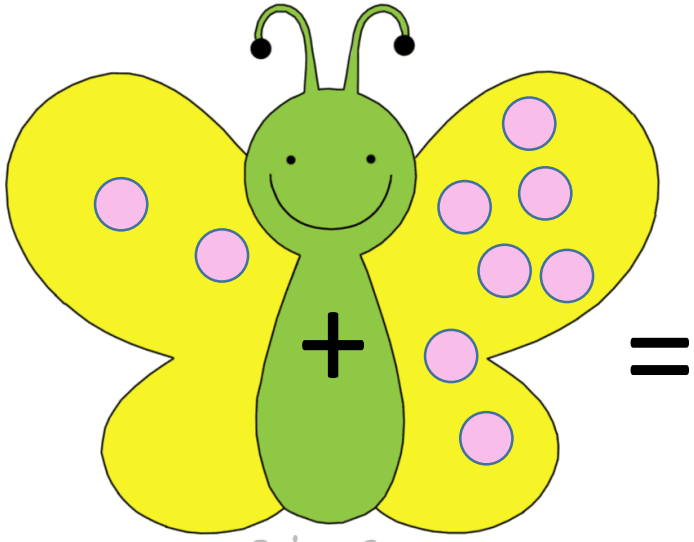

Spire Gro

Hvor mange rosa prikker

+ =

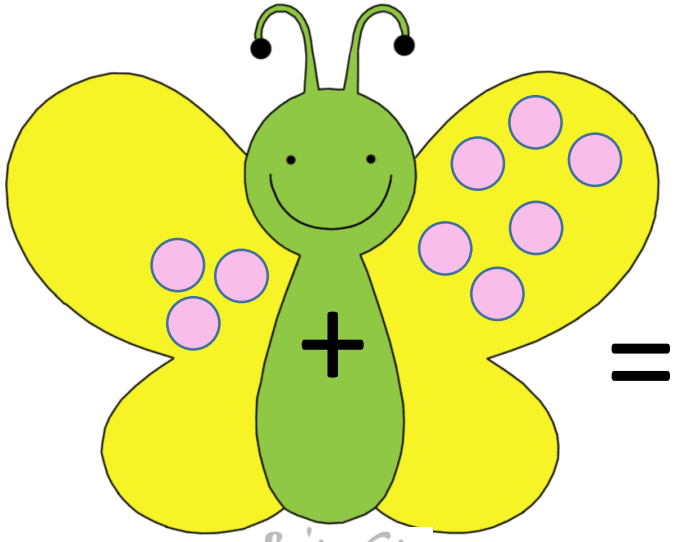

Spire Gro

Hvor mange rosa prikker

+ =

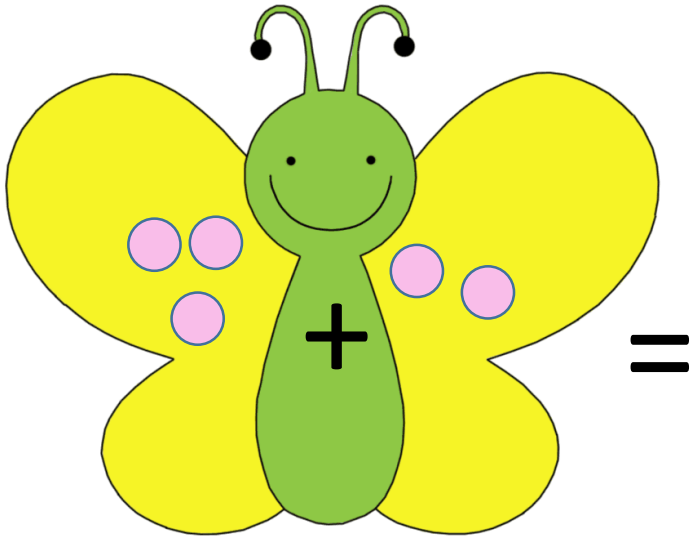

Spire Gro

Hvor mange rosa prikker

+ =

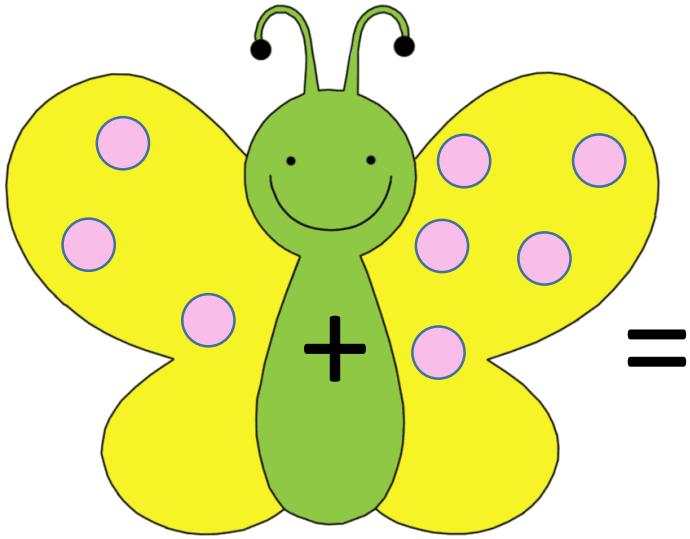

Spire Gro

Hvor mange rosa prikker

+ =

Spire Gro

9

Spire Gro

9

Spire Gro

8

Spire Gro

5

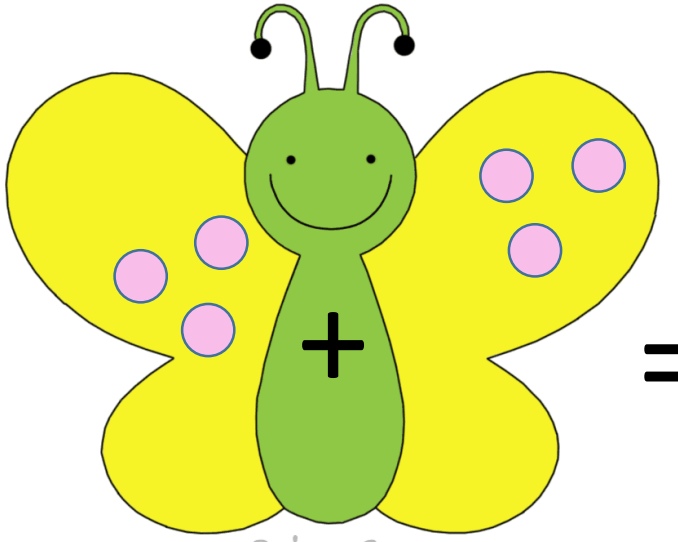

Spire Gro

Hvor mange rosa prikker

+ =

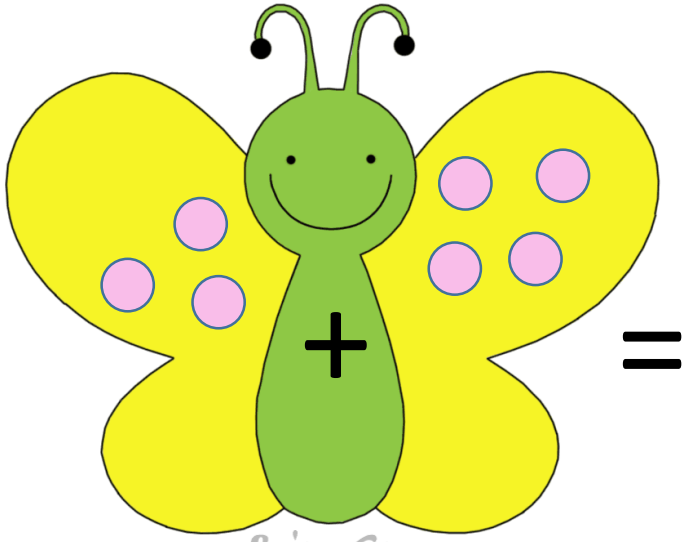

Spire Gro

Hvor mange rosa prikker

+ =

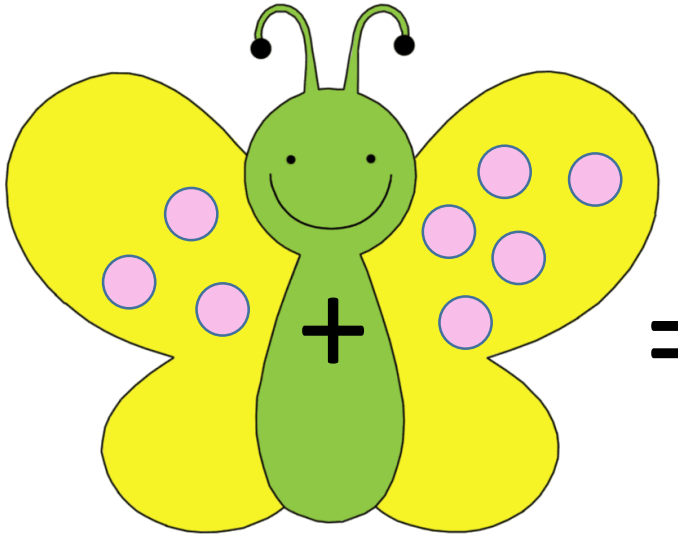

Spire Gro

Hvor mange rosa prikker

+ =

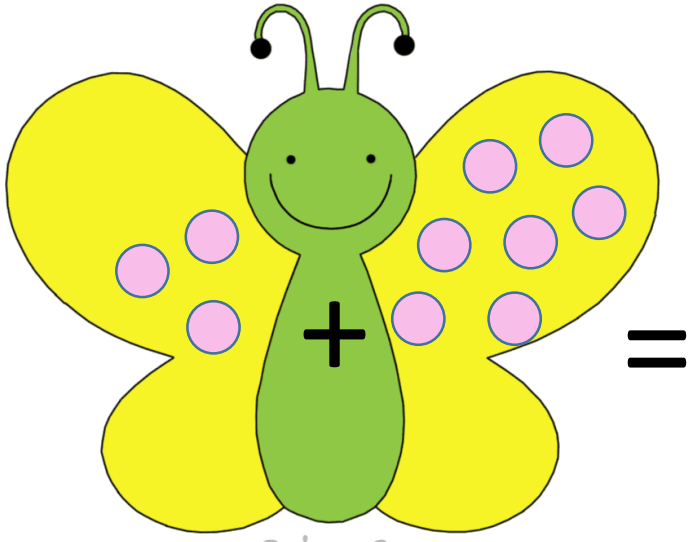

Spire Gro

Hvor mange rosa prikker

+ =

Spire Gro

7

Spire Gro

6

Spire Gro

10

Spire Gro

8

Spire Gro

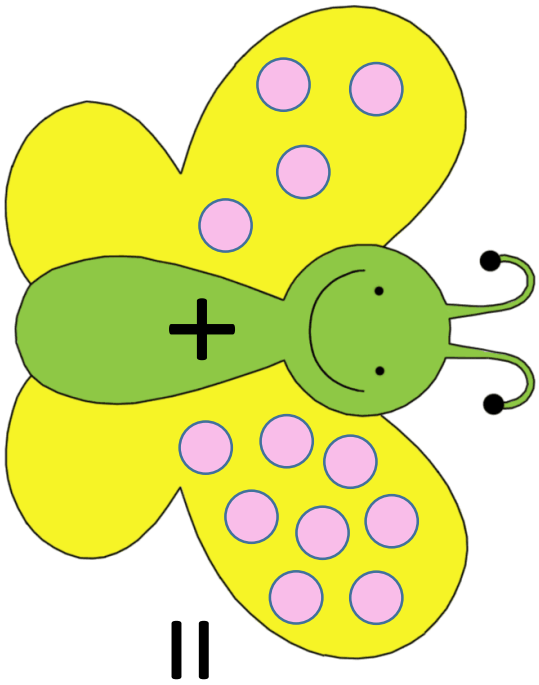

Hvor mange rosa prikker

Spire Gro

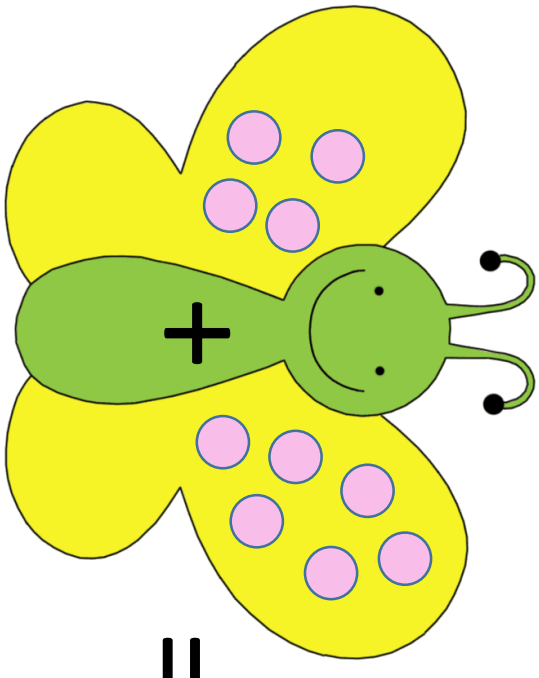

Hvor mange rosa prikker

Spire Gro

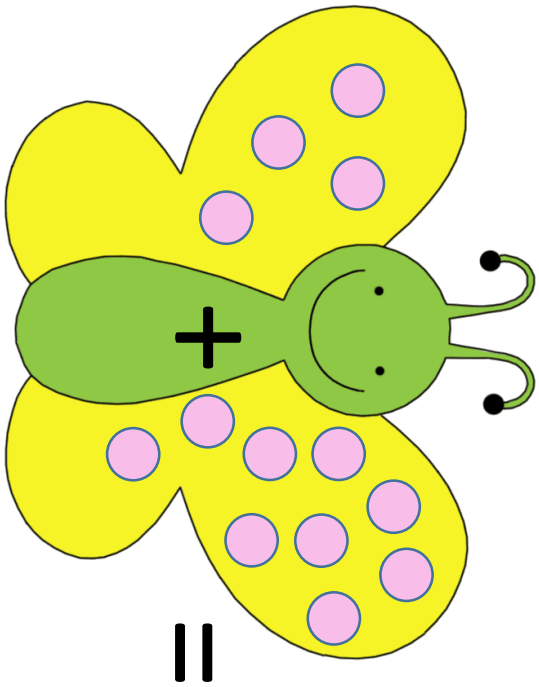

Hvor mange rosa prikker

Spire Gro

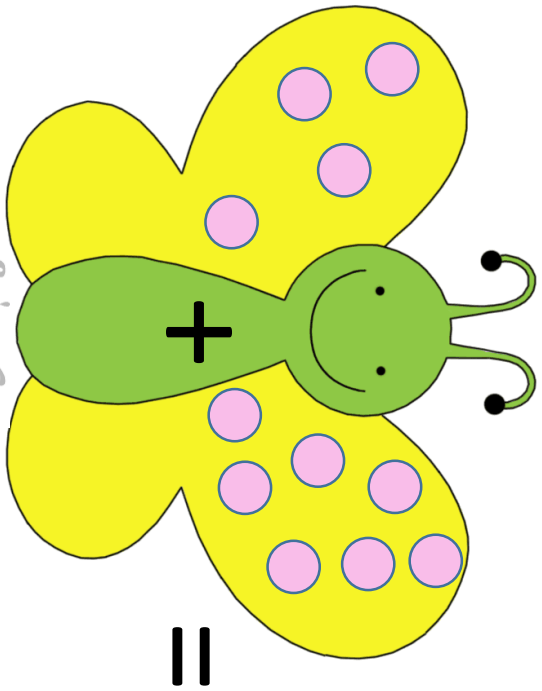

Hvor mange rosa prikker

Spire Gro

11

Spire Gro

10

Spire Gro

13

Spire Gro

12

Spire Gro

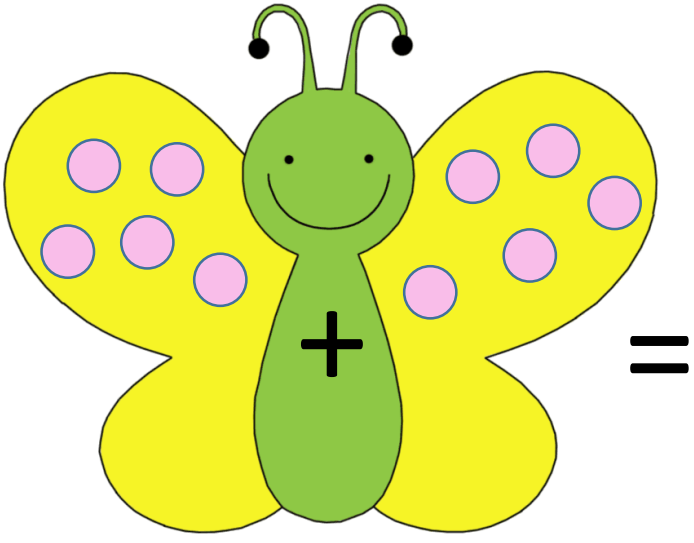

Hvor mange rosa prikker

+ =

Spire Gro

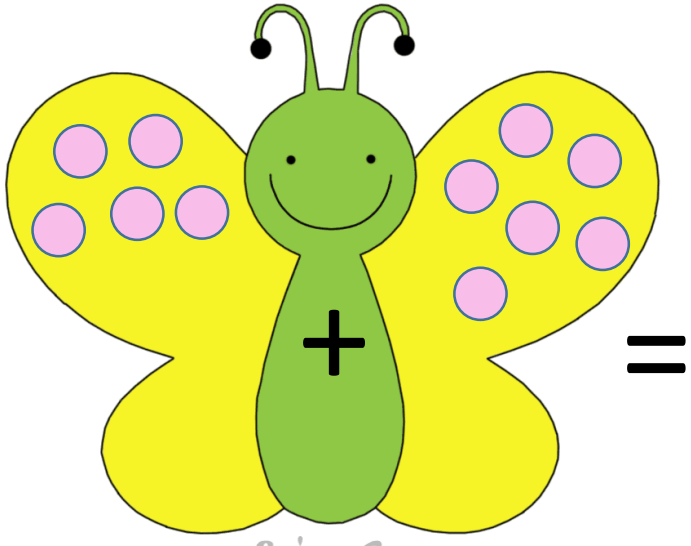

Hvor mange rosa prikker

+ =

Spire Gro

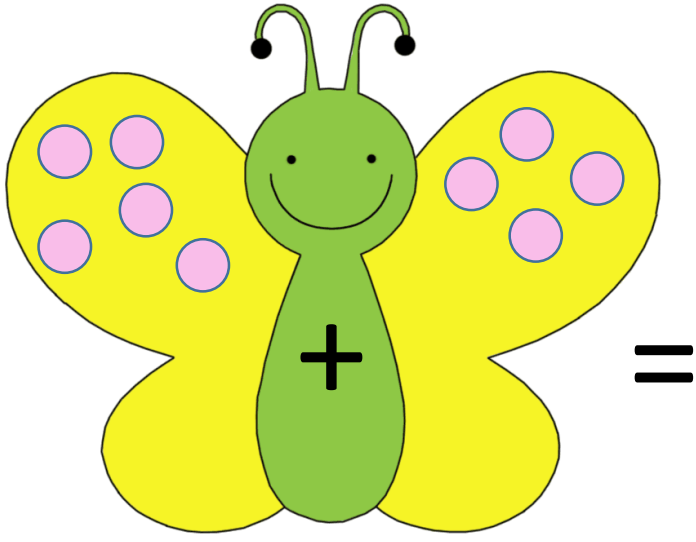

Hvor mange rosa prikker

+ =

Spire Gro

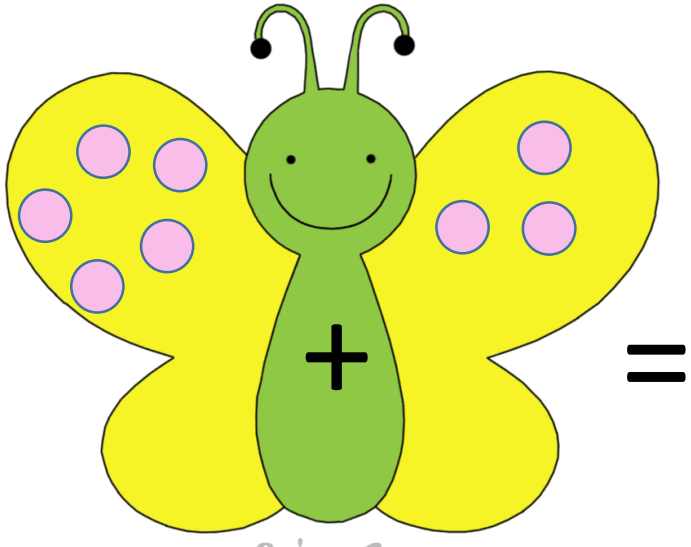

Hvor mange rosa prikker

+ =

Spire Gro

11

Spire Gro

9

Spire Gro

8

Spire Gro

9

Spire Gro

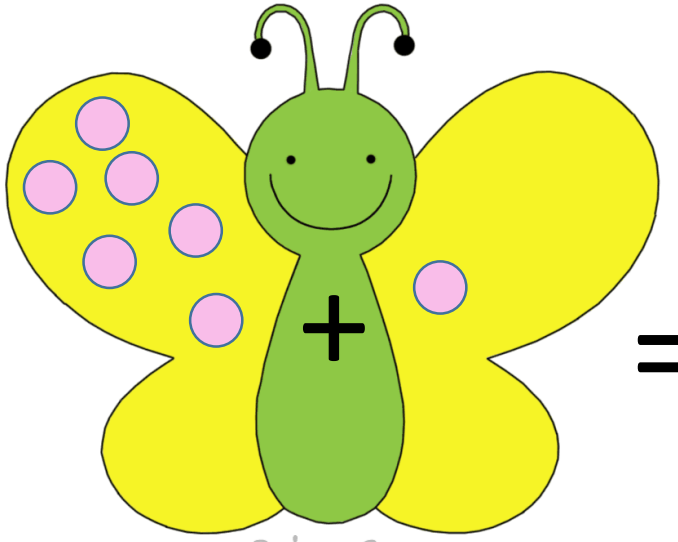

Hvor mange rosa prikker

+ =

Spire Gro

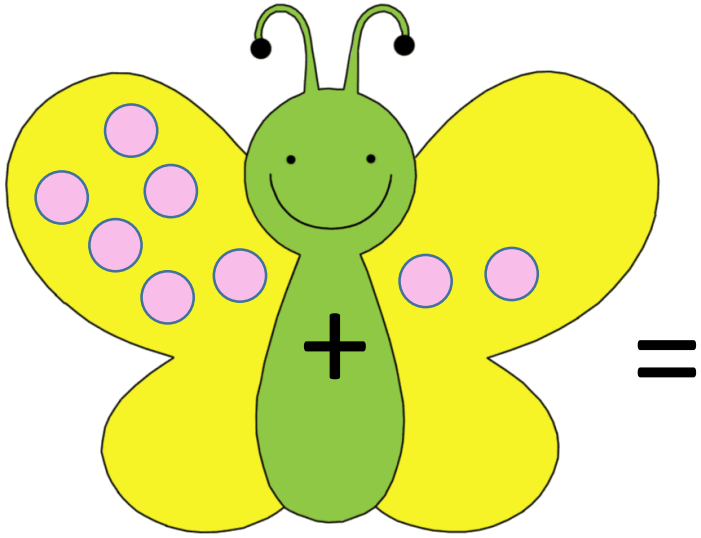

Hvor mange rosa prikker

+ =

Spire Gro

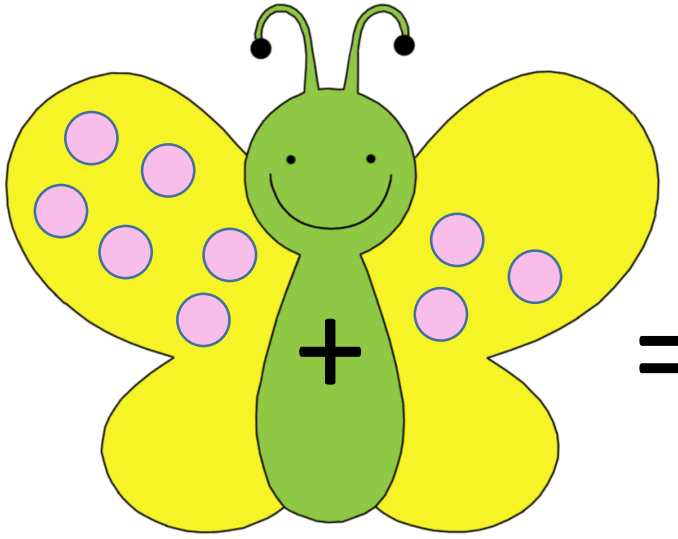

Hvor mange rosa prikker

+ =

Spire Gro

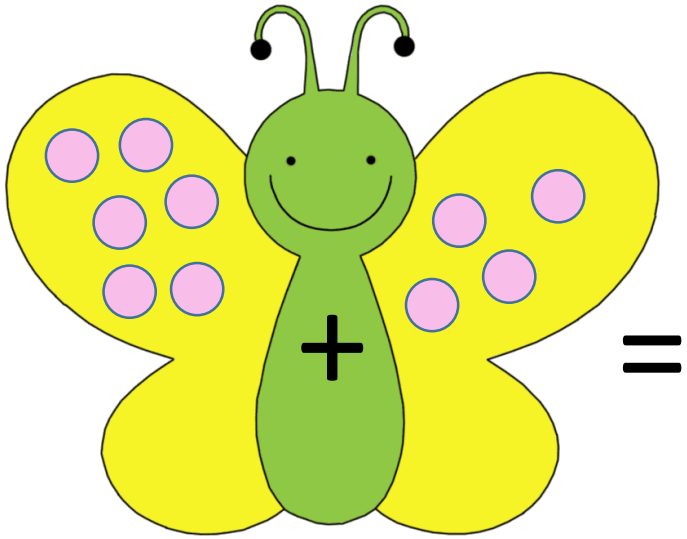

Hvor mange rosa prikker

+ =

Spire Gro

8

Spire Gro

7

Spire Gro

10

Spire Gro

9

Spire Gro

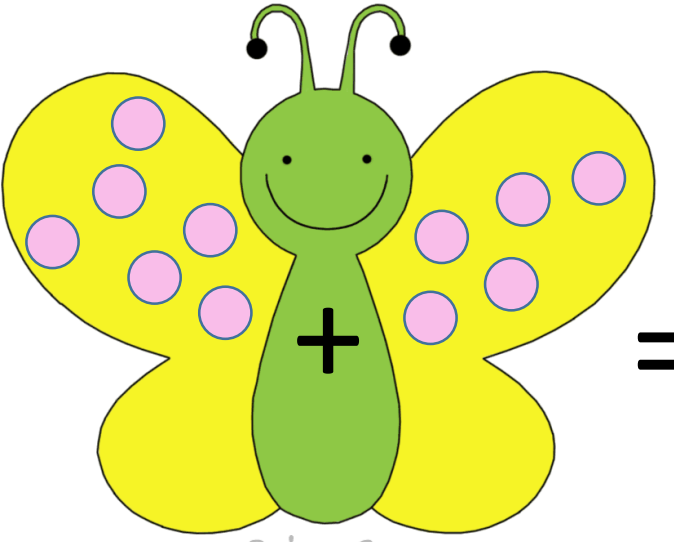

Hvor mange rosa prikker

+ =

Spire Gro

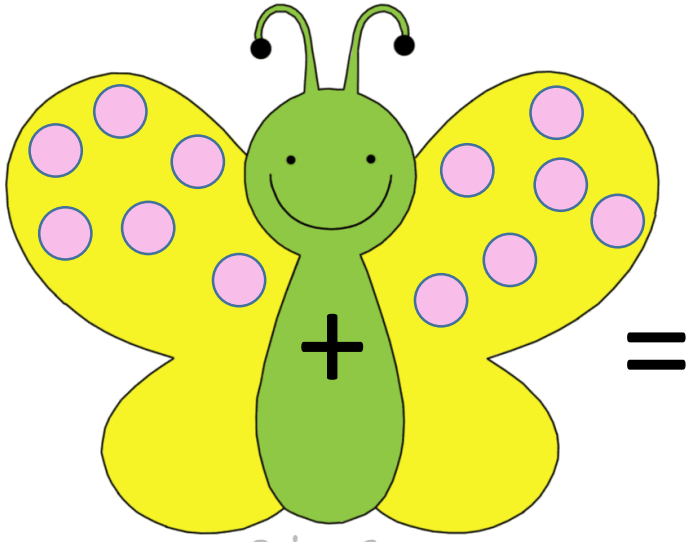

Hvor mange rosa prikker

+ =

Spire Gro

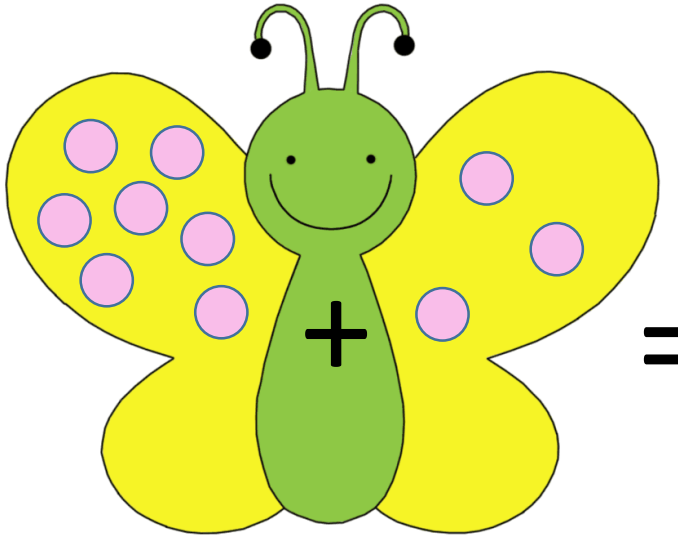

Hvor mange rosa prikker

+ =

Spire Gro

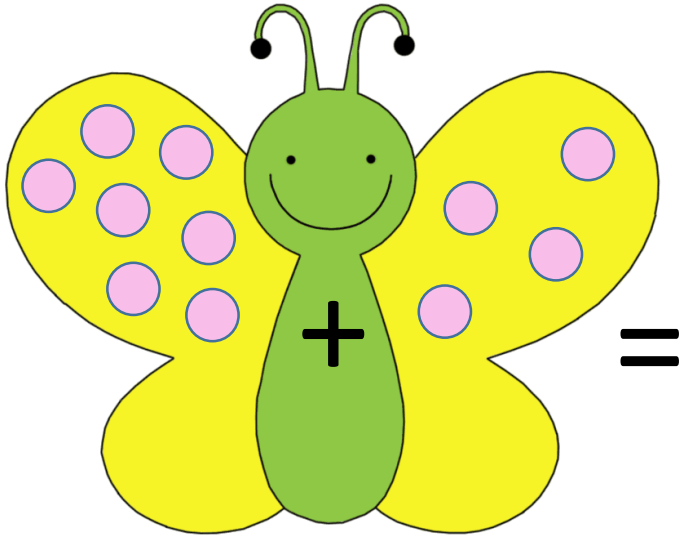

Hvor mange rosa prikker

+ =

Spire Gro

12

Spire Gro

11

Spire Gro

11

Spire Gro

11

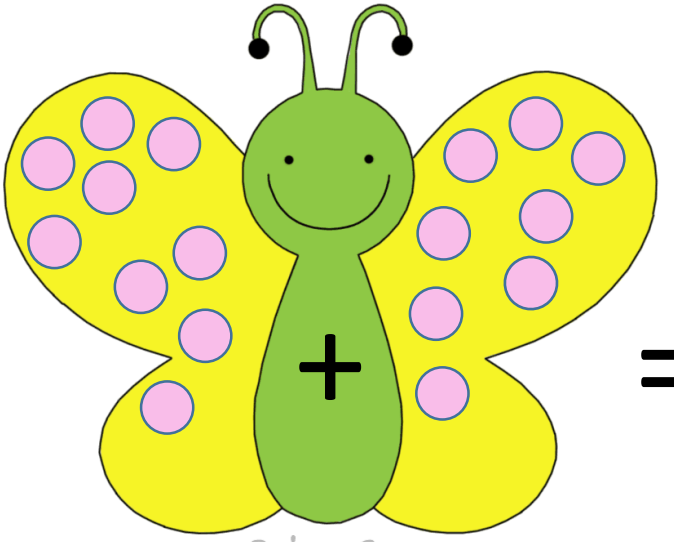

Spire Gro

Hvor mange rosa prikker

+ =

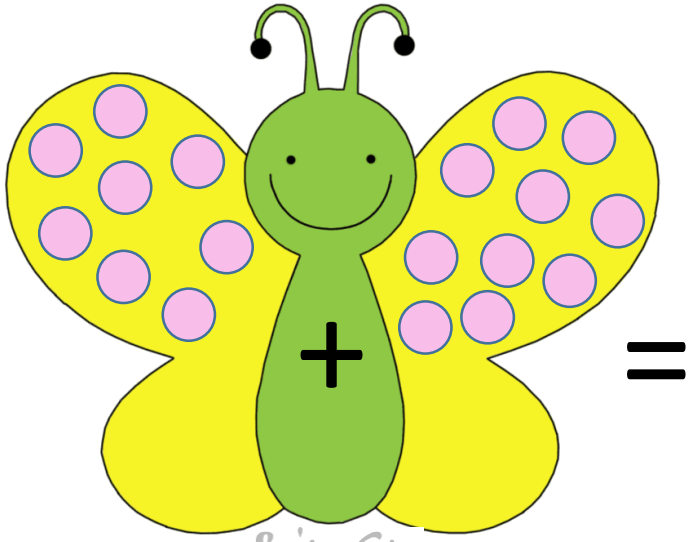

Spire Gro

Hvor mange rosa prikker

+ =

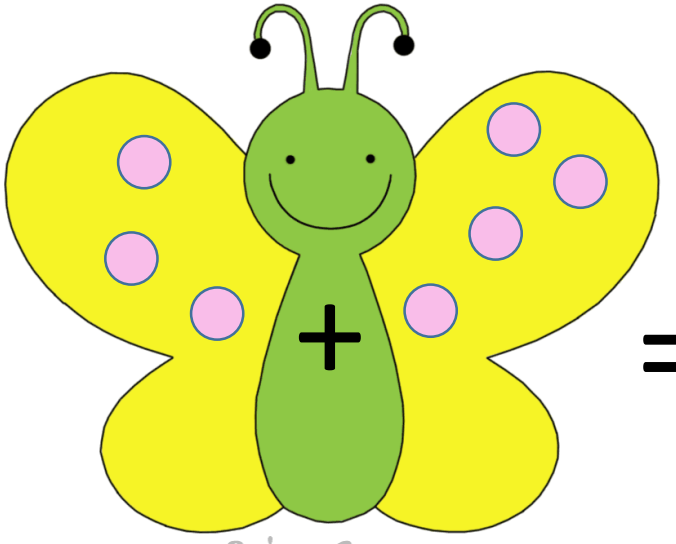

Spire Gro

Hvor mange rosa prikker

+ =

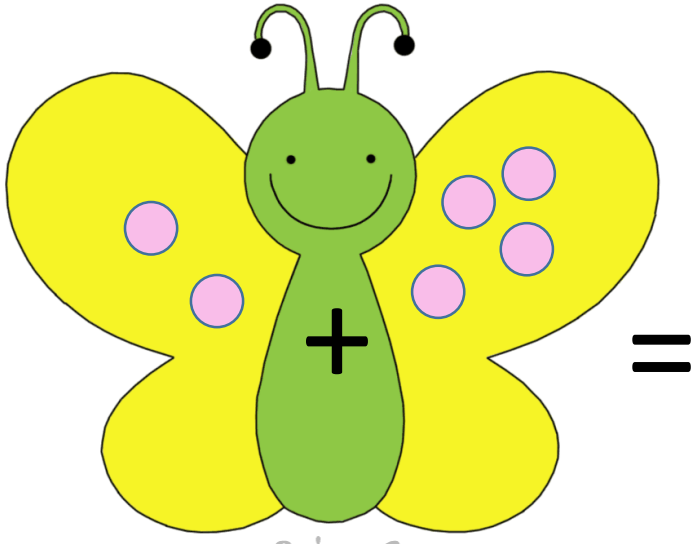

Spire Gro

Hvor mange rosa prikker

+ =

Spire Gro

18

Spire Gro

17

Spire Gro

6

Spire Gro

7

Spire Gro

# Tallkort

# 1-20

1

Spire Gro

2

Spire Gro

3

Spire Gro

4

Spire Gro

5

Spire Gro

6

Spire Gro

7

Spire Gro

8

Spire Gro

9

Spire Gro

10

Spire Gro

11

Spire Gro

12

Spire Gro

13

Spire Gro

14

Spire Gro

15

Spire Gro

16

Spire Gro

17

Spire Gro

18

Spire Gro

19

Spire Gro

20

Spire Gro