Kortstokk
addisjon og subtraksjon

Print ut arket. Lamineres gjerne for bedre holdbarhet.

Ta ut billedkortene fra en kortstokk

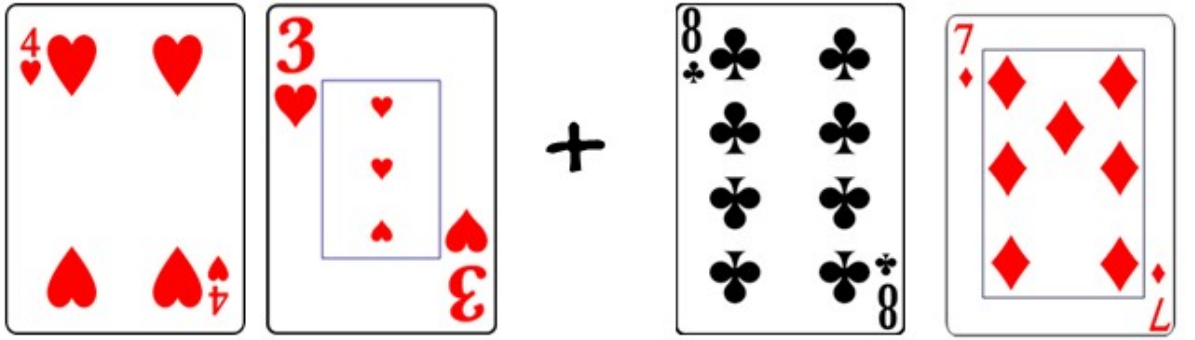

Be elevene legge tallkort i hvert felt. Ett kort på enerplass og ett kort på tierplass.
Dette blir til tall. Elevene skal så summerer kortene.

+

= 43+87= 130

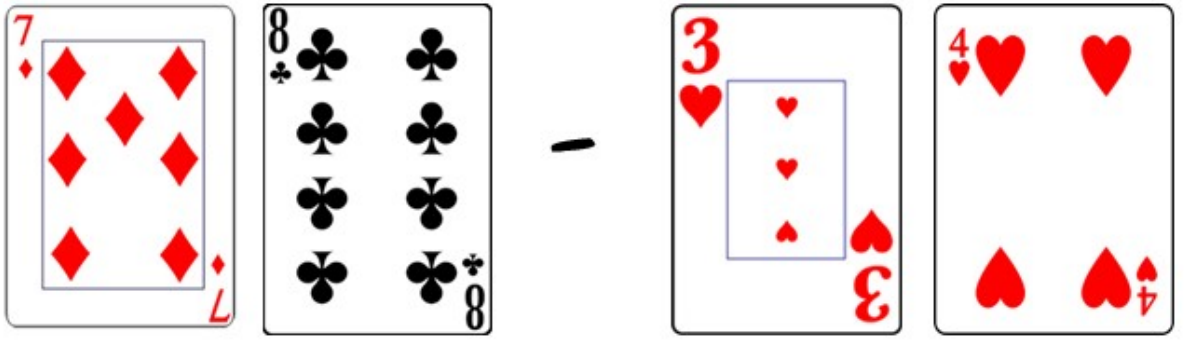

-

= 78-34= 44

Kortstokkaddisjon

=

+

Spinte Gro

Kortstokkaddisjon

=

+

Spinte Gro

Spire Gro

Kortstokkaddisjon

+

=

Spire Gro

Kortstokkaddisjon

+

=

Spire Gro

Kortstokkaddisjon

+

=

Kortstokkaddisjon

Spire Gro

Kortstokkaddisjon

Spire Gro

Kortstokkaddisjon

Spire Gro

−

=