Kan du løse haioppgaven?

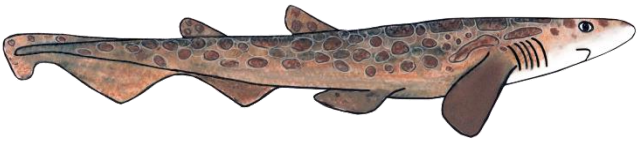

= 5

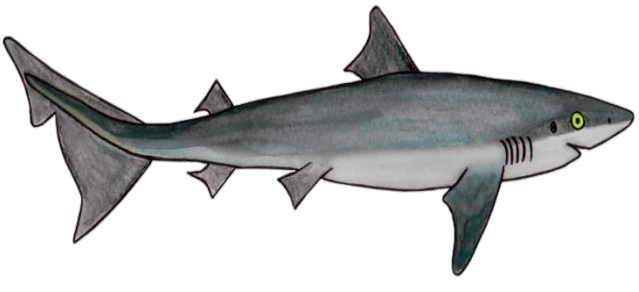

= 5 +

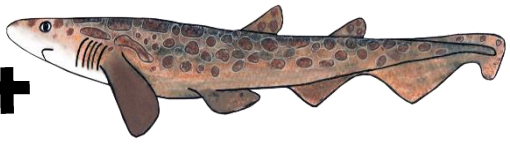

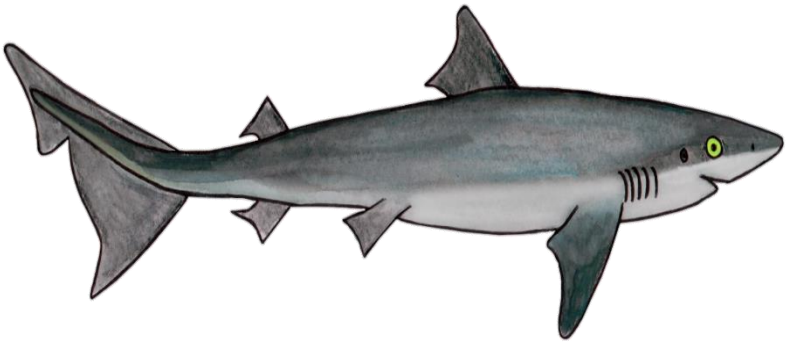

=

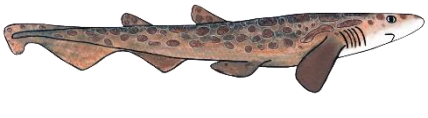

+

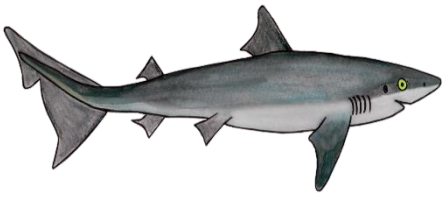

=

Gro Wollebæk

Kan du løse haioppgaven?

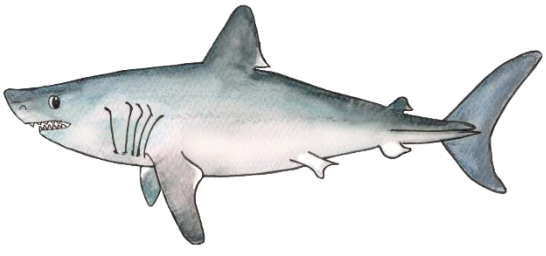

= 4

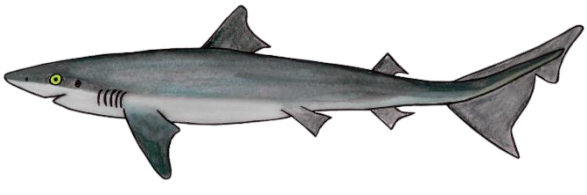

= 5 +

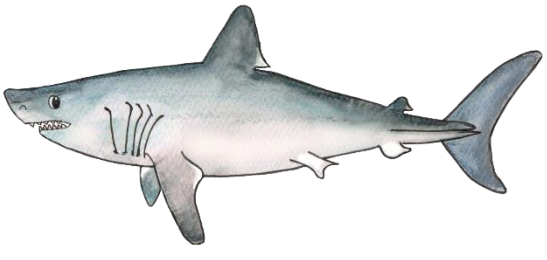

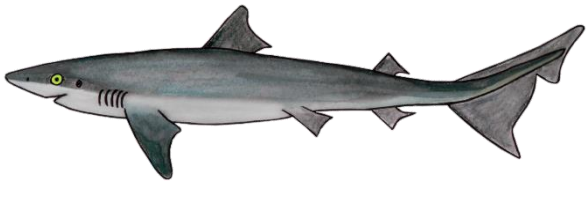

= ☐

Gro Wollebæk

Kan du løse haioppgaven?

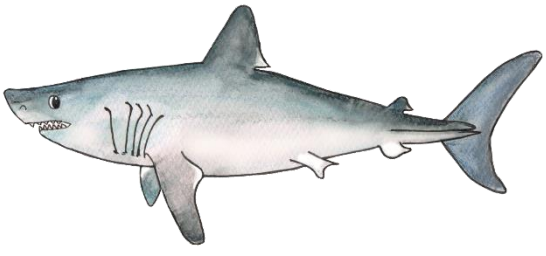

= 4

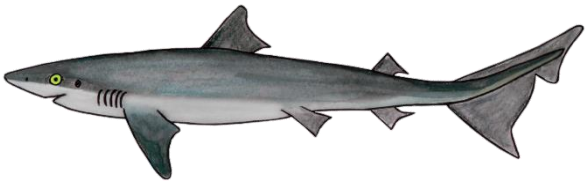

= 5 +

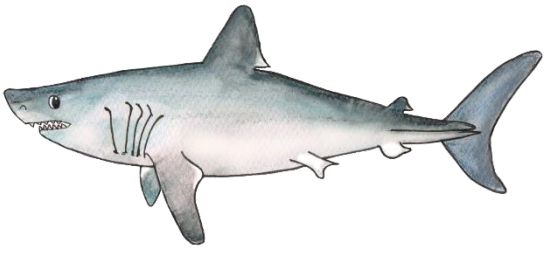

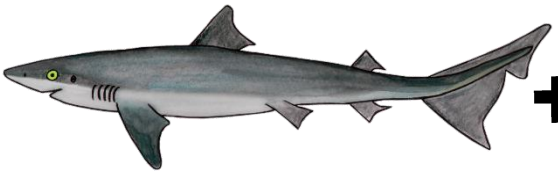

+

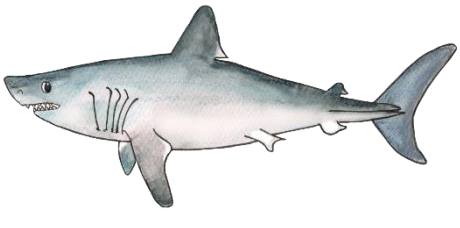

=

Gro Wollebæk

Kan du løse haioppgaven?

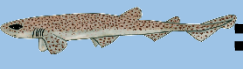 =2 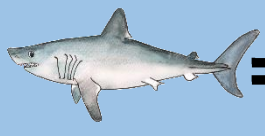 =4 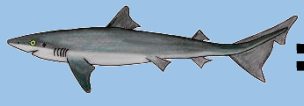 =6 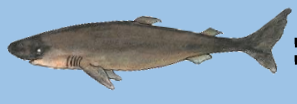 =8

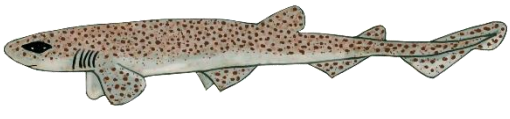 + 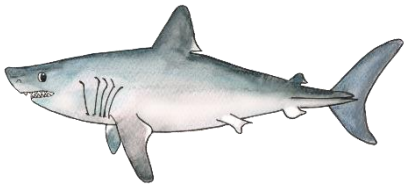 = ☐

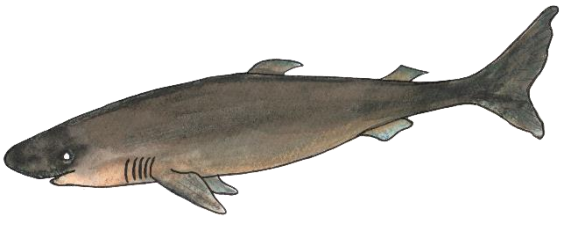 - 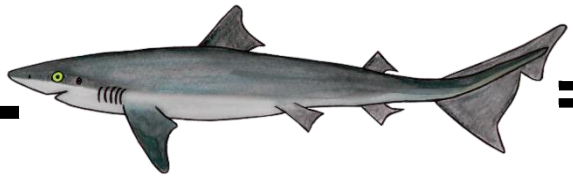 = ☐

Gro Wollebæk

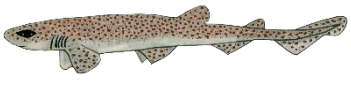 + 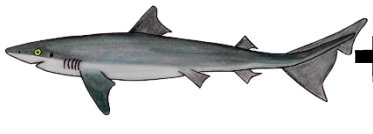 + 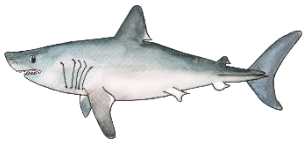 = ☐

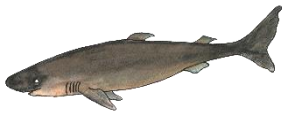 + 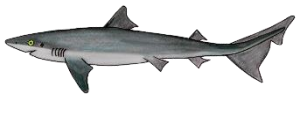 - 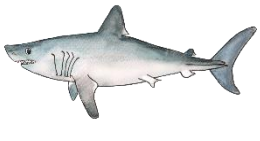 = ☐

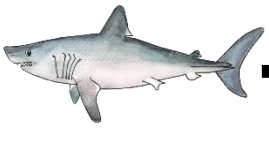 - 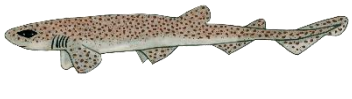 + 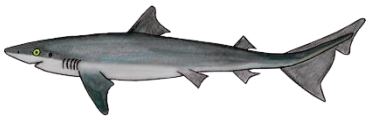 = ☐

Kan du løse haioppgaven?

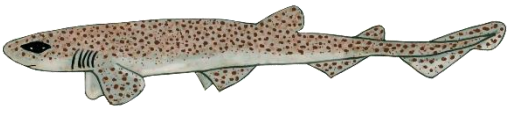 + 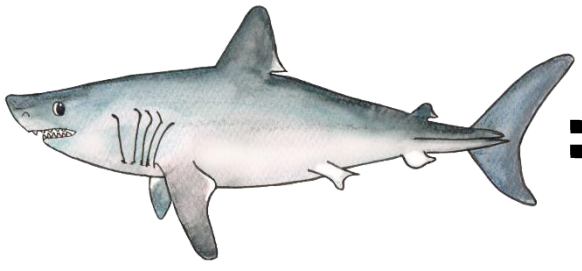 = 5

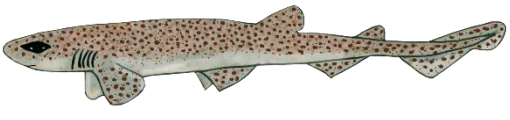 - 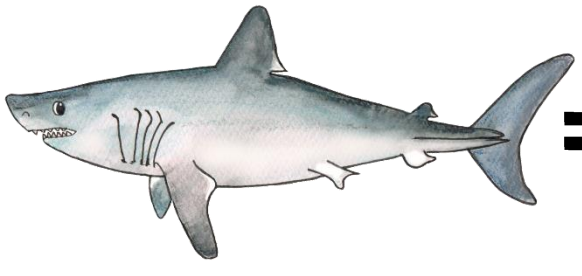 = 1

Gro Wollebæk

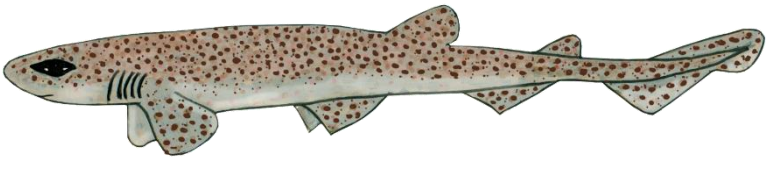 = ☐

Kan du løse haioppgaven?

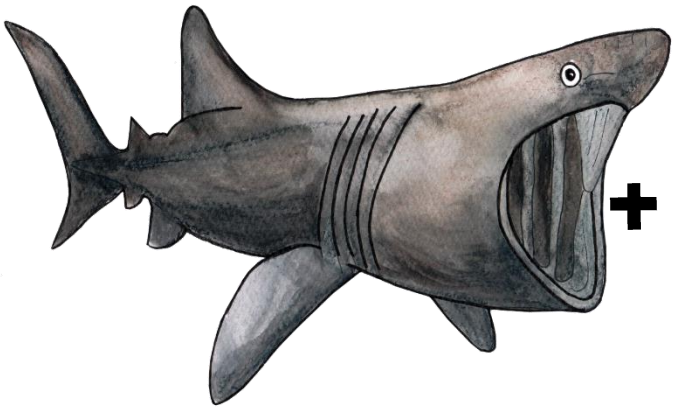

+

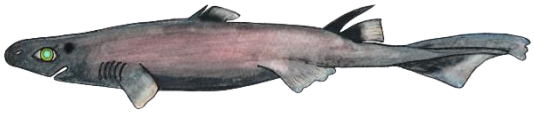

= 6

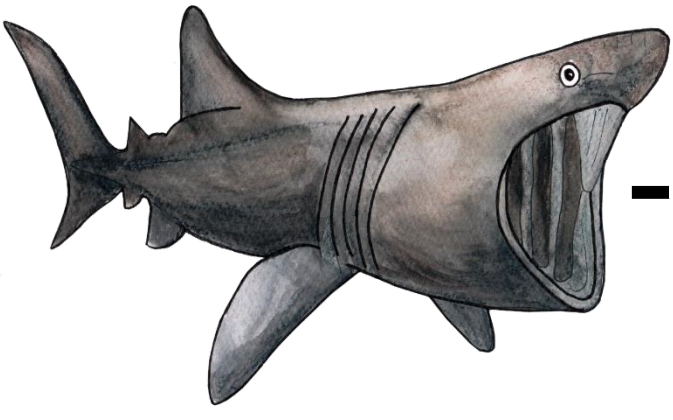

–

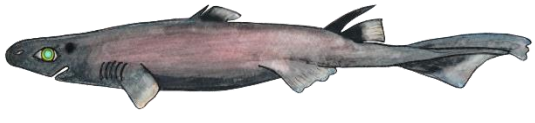

= 2

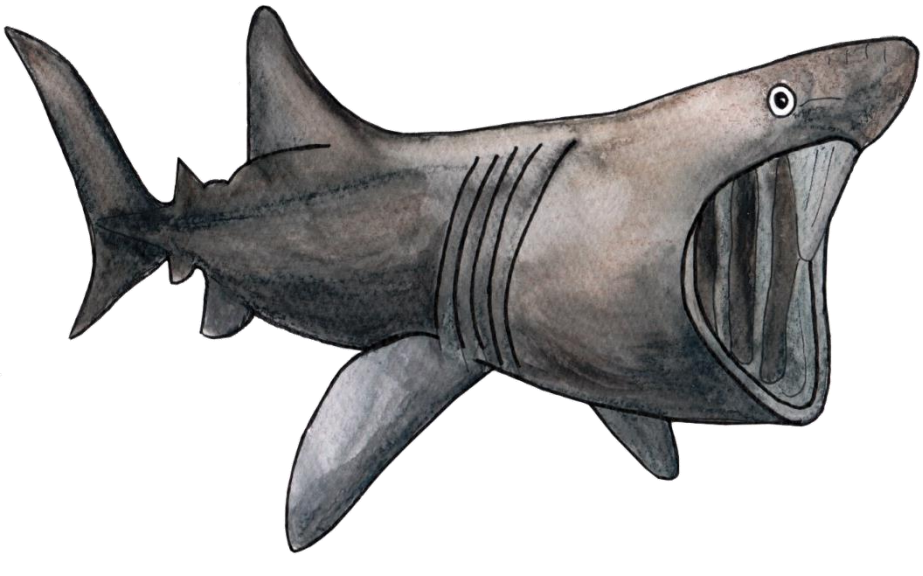

= ☐

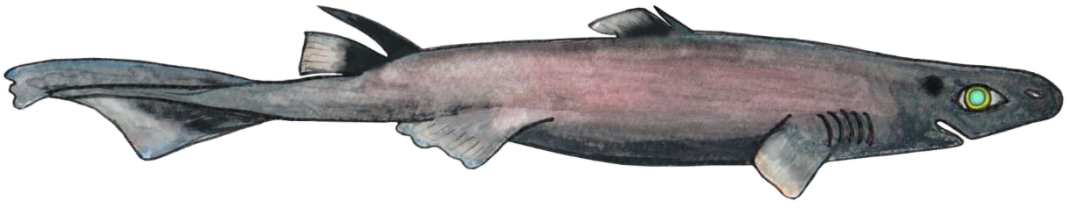

= ☐

Gro Wollebæk

Kan du løse haioppgaven?

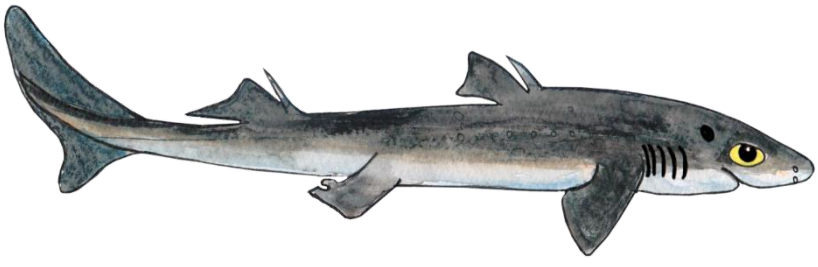

= 5

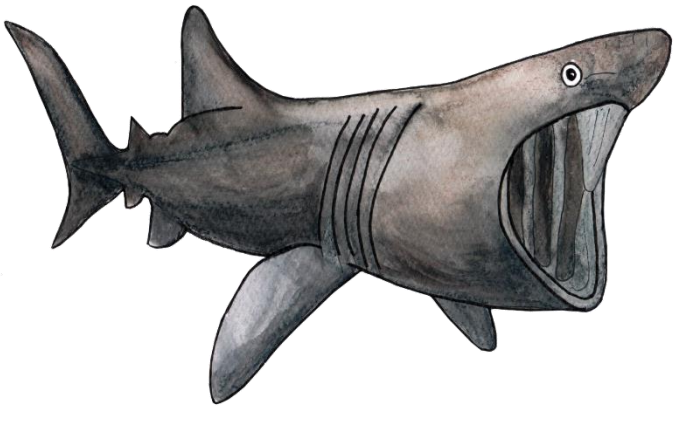

= 5 +

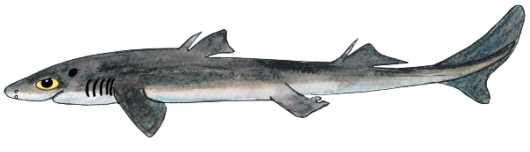

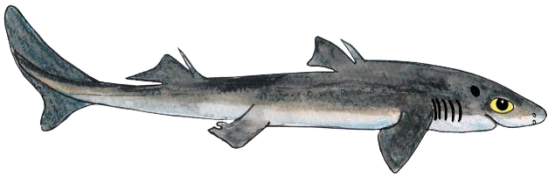

= 1 +

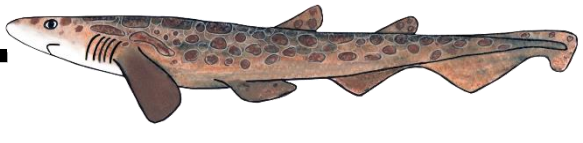

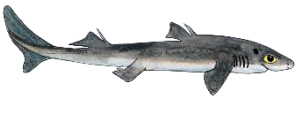

+

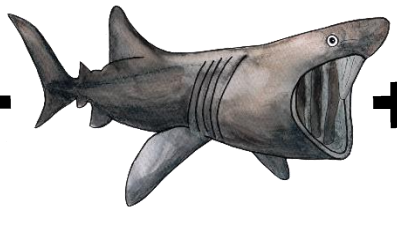

+

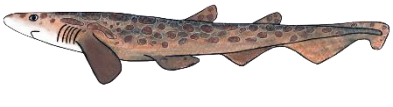

= ☐

Gro Wollebæk

Kan du løse haioppgaven?

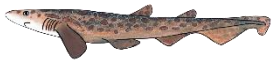 + 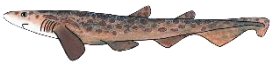 = 10 = 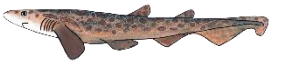 ☐

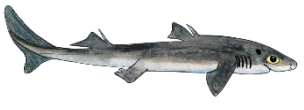 + 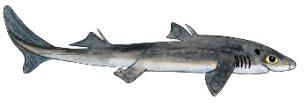 = 8 = 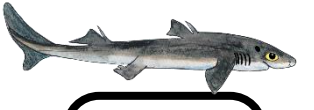 ☐

Gro Wollebæk

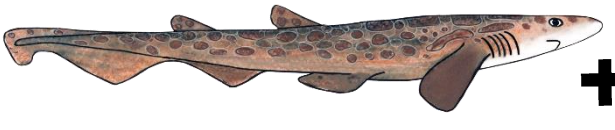 + 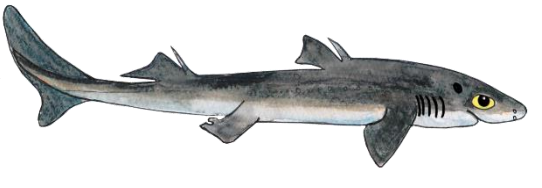 = ☐

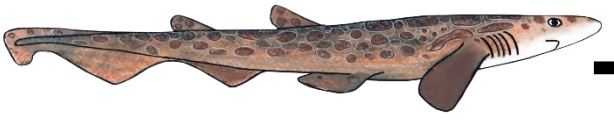 - 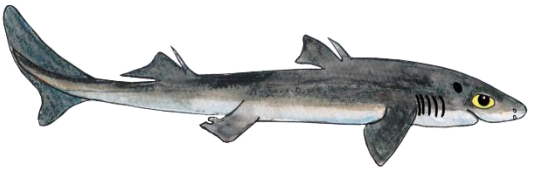 = ☐